MATHEMATICS

STANDARD FIVE

TERM - I

CHAIRPERSON

B. TAMILSELVI
Senior Lecturer
DIET, Triplicane
Chennai 600 005.

REVIEWER

P. RAMALINGAM
Senior Lecturer
DIET, Kilpennathur
Thiruvannamalai District.

AUTHORS

S. Rajendran
Head Master
P.U.M. School, Kallanatham
Chinna Salem, Villupuram Dist.

R. Savitha
Head Master
P.U.P. School, Kilpennathur(East)
Thiruvannamalai District.

M. Vijayalakshmi
Secondary Grade Assistant
Muthiah Primary School
Allinagaram, Theni Dist.

Maria Xavier
Secondary Grade Assistant
St. Bede's Anglo-Indian Hr. Sec. School,
Santhome, Chennai.

Hebzibah
Post Graduate Teacher
St. Michales Academy
Adayar, Chennai.

Sudha M. Cherian
Post Graduate Teacher
Rosary Matric. Hr. Sec. School,
Santhome, Chennai.

Layout

Shiv Anand, Chennai. *R. Raja, Gudalur - 625518.*

1 Shapes

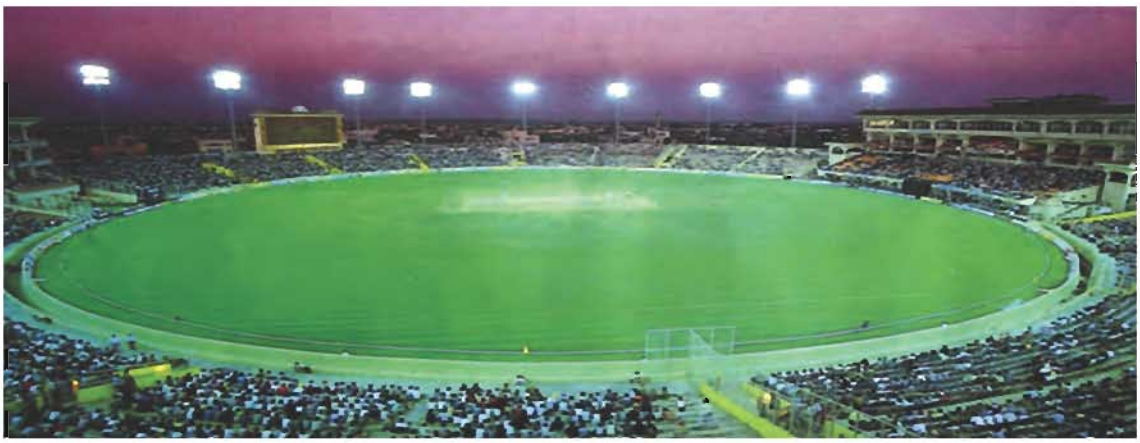

Ravi, Rahul and Rani are excitedly talking about the recently concluded cricket match.

RAVI : Did you watch the cricket match yesterday on T.V.

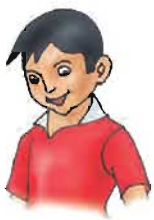

RAHUL : Yesterday, my uncle took me to the stadium and I saw the match live.

RANI : How was the crowd at the stadium?

RAHUL : The crowd was enjoying the match.

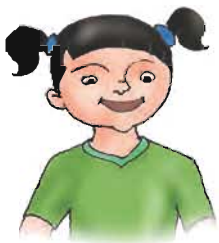

RAVI : What was the shape of the stadium and the pitch?

RAHUL : The oval-shaped stadium was packed with people and the two teams batted and bowled very well on the rectangular pitch.

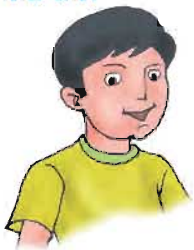

RANI : What is the shape of the cricket stumps?

RAHUL : It is cylindrical in shape.

RAVI : What is the shape of the ball?

RAHUL : The ball is spherical in shape.

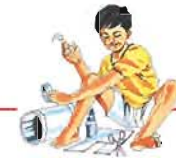

Activity

Write the shapes of the things which are around you.

Things	Shapes	Things	Shapes
Pencil		Globe	
Marble		Note book	
Chalk box		Match box	
Dice		Football	

Net of a Cuboid

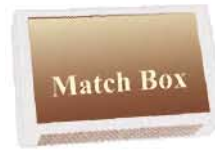

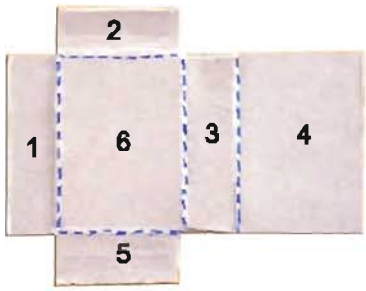

Have you seen a match box?
How many sides does it have?

Open out the folds of a match box. Mark the faces with numbers 1, 2, 3, 4, 5 and 6 on the match box as shown in the figure and remove the extra flaps and count the number of faces. Yes it has 6 faces. What is the shape of each face? Each face is a rectangle.

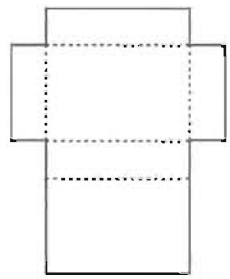

If a match box is opened out and unfolded,it gives a flat shape. The unfold flat shape is called the net of the match box

This shape when folded gives us the match box.

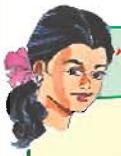

A net is a two dimensional figure which can be folded to form a three dimensional figure.

Try these

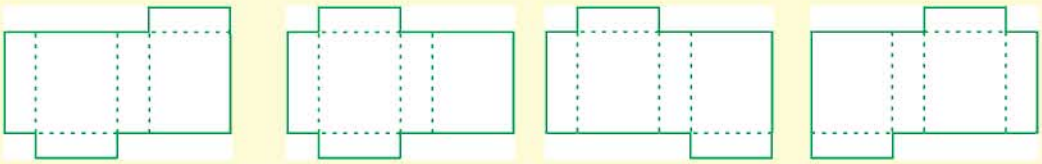

By folding along the dotted lines of the given shapes, find out which of these can be made into a box. Put a tick (✓) mark for the correct options.

Net of a cube

Six squares of equal size form a cube shaped box, when folded along the dotted lines.

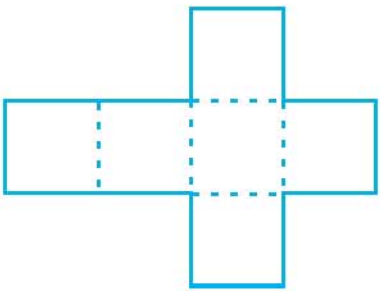

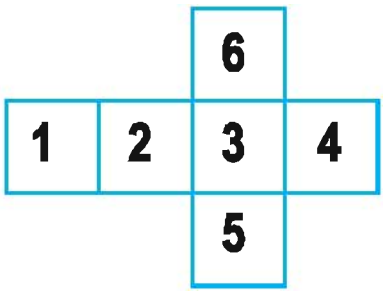

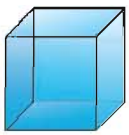

Hence six equal squares form the net of a cube.

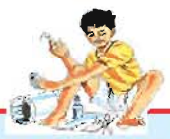

Activity

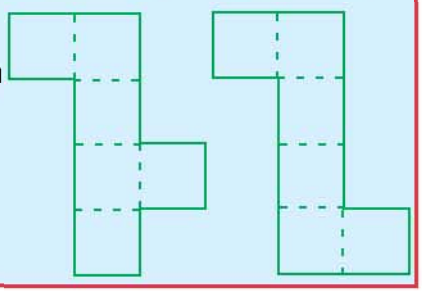

Ramu wants to make a paper cube. He knows that all the faces of a cube are squares. He draws two different shapes as shown below.

- Will both of these shapes fold to form a cube?
- Draw atleast two other shapes which can be folded into a cube.

Net of an open box

Two ways to make open boxes with faces (sides) in the shape of rectangle and square are given to you.

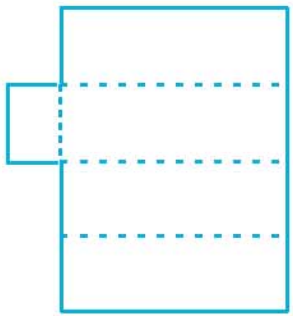

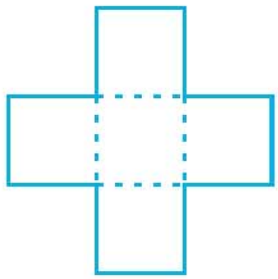

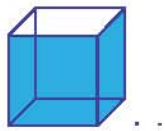

- Find out two more ways of making open boxes using the rectangle / square faces.

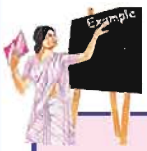

The net of a cube is given.

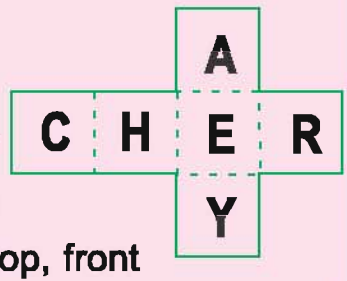

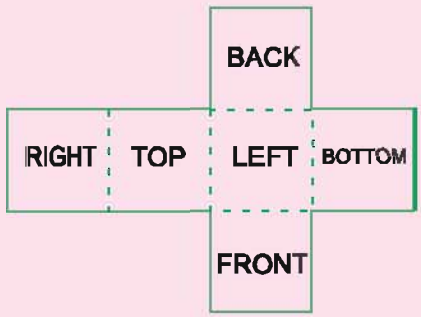

If this net is folded to make a cube in such a way that the alphabet R is at bottom, then which letters of the alphabet will be on the top, front and right sides of the cube.

From the picture of the cube

Top side should be **H**

Front side should be **Y**

Right side should be **E**

Net of a cylinder

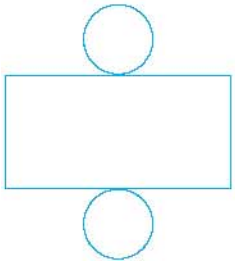

Consider a rectangle and two circles of equal size.

Join the two edges of a rectangle breadthwise in such a way that the length of the rectangle forms the boundary of one circle at the upper end and the other circle at the bottom. The figure thus formed is a cylinder.

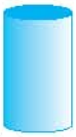

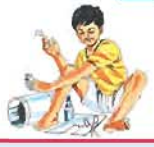

Activity

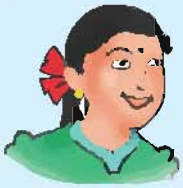

Take a string and measure the upper circle.

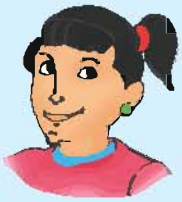

Take another string and measure the bottom circle.

Both are exactly the same and equal to the length of the rectangle.

The length of the rectangle forms the boundary of the circle. Both of them are equal in length.

Net of a cone

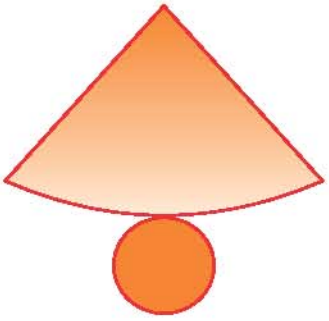

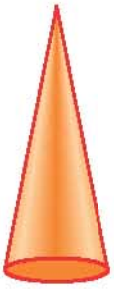

Look at the figure.

Join both the sides of the portion of a circle in such way that the arc of the circle falls on the boundary of the circle attached at the bottom.

The figure thus formed is a cone.

The length of the arc forms the boundary of the circle. Both of them are equal in length.

Activity

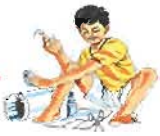

Match the net with the shape by arrow mark which you will get when folded.

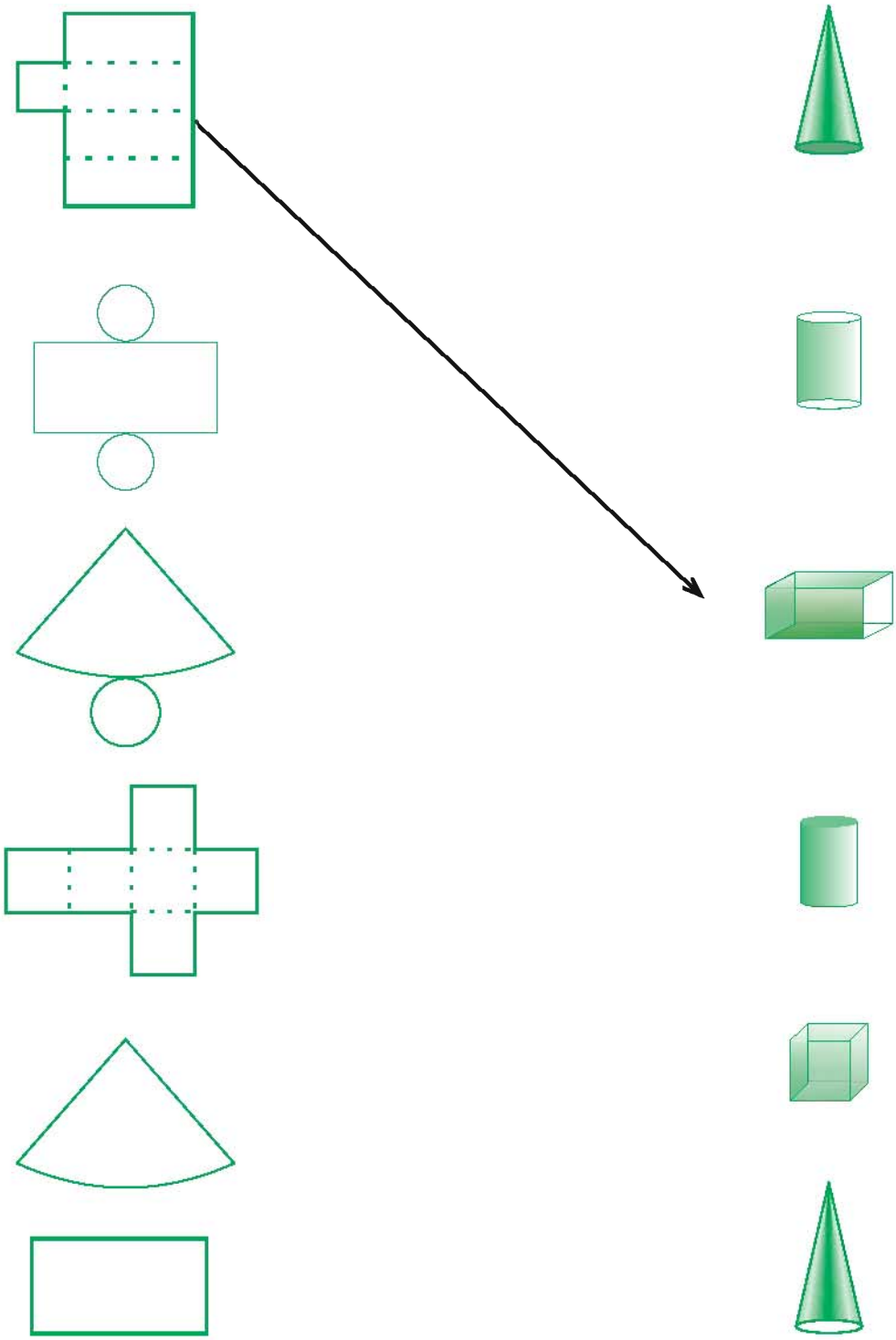

Floor maps

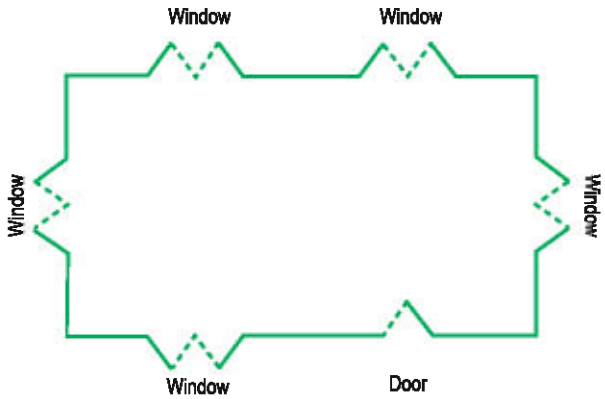

To make a house, a floor map is necessary. Here is a floor map of a house.

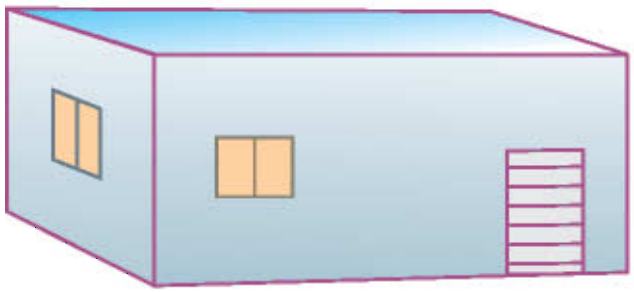

This house has got one window and one door in the front, two windows at the back, one window on the left and other on the right side of the house. The view of the house drawn using the above floor map is shown below.

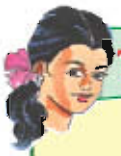

A special way of drawing the house which is deep to show the length, width and height is called a deep drawing.

Try these

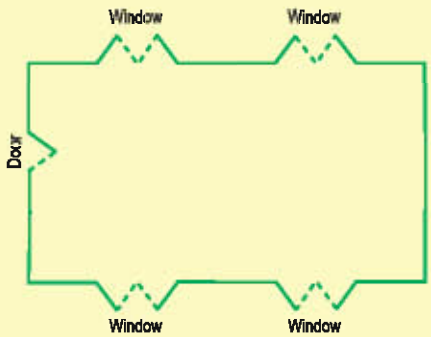

Put a tick (✓) mark for the correct deep drawing of the given floor map.

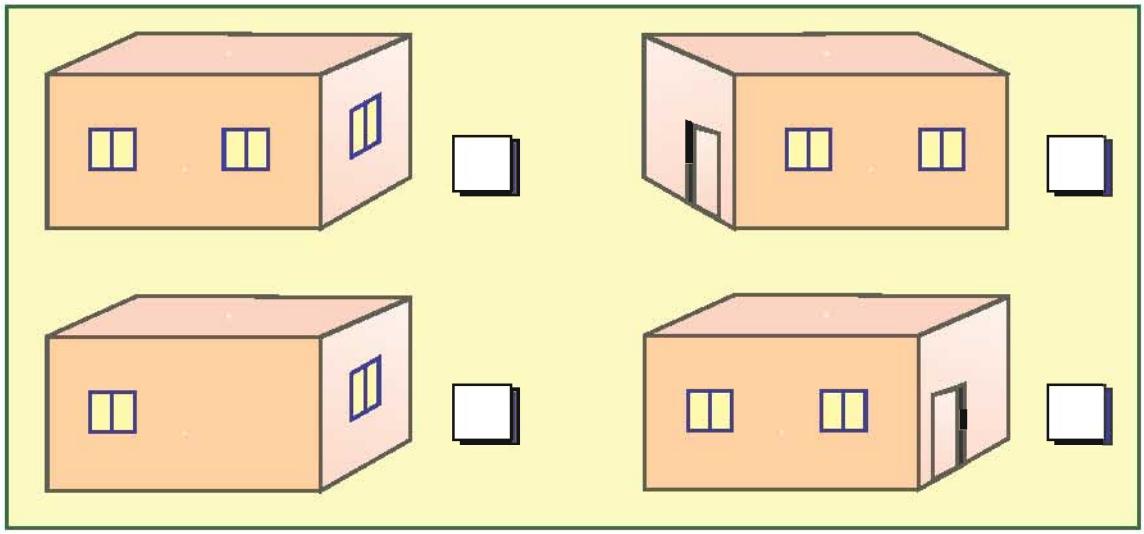

Drawing 3-D Shapes from 2-D Shapes

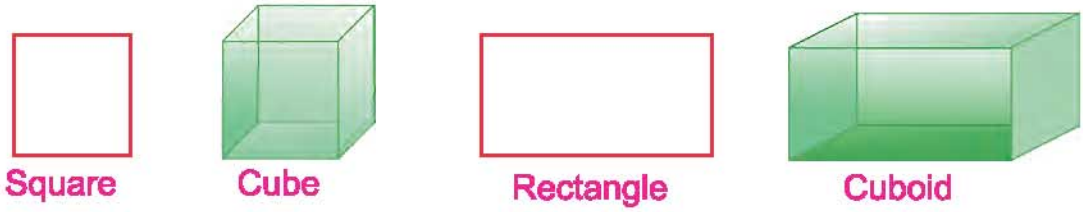

These are some of the two dimensional shapes. Now we are going to draw three dimensional geometric figures.

Any object that takes up space is called a three dimensional object.

Drawing of cube through squares

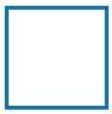 Draw a square on a paper.	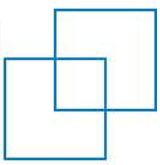 Draw another square as shown in the diagram.
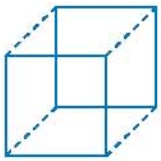 Draw dotted lines joining the corresponding corners as shown in the diagram.	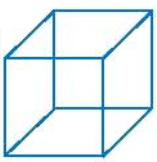 Draw perfect lines over the dotted lines.

Activity : Use the above procedure to draw a cuboid using rectangles.

Perspective view

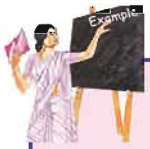

Perspective view is the view of a three dimensional object on a 2-D surface.

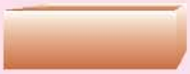

The front view of a thin metal plate is given. Make a perspective sketch of the metal plate.

Step 1 : Take a sheet of paper. Draw the front view of the metal plate and mark a point (•) above the figure as shown below. 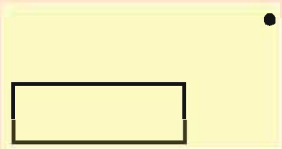	Step 2 : Join the three corners with the point as shown below. 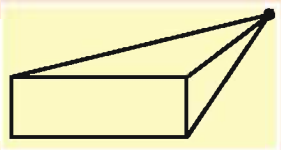
Step 3 : Draw a line across and extend it down as given in the diagram. 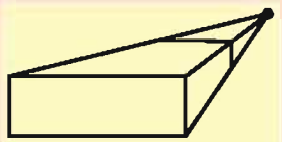	Step 4 : Erase the lines outside the new lines drawn. 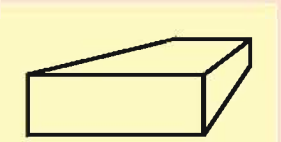

This is one of the perspective views of the metal plate.

Group Activity

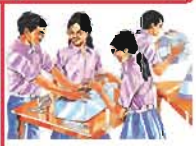

You can take different points outside the metal plate. Corresponding to each point, you will get different views of the three dimensional object.

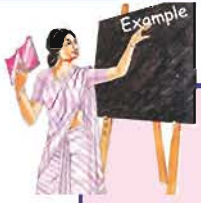

Draw the right view and front view of the 3-D object shown.

Object

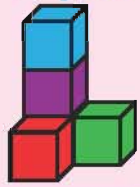

Right view

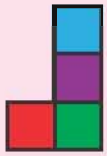

Front view

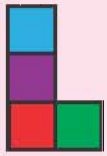

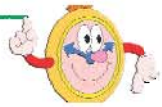

Practice Time

Draw the right view and front view of the 3-D objects shown.

3-D objects	Right view	Front view
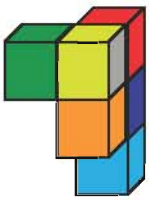		
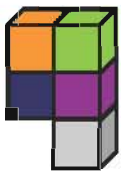		
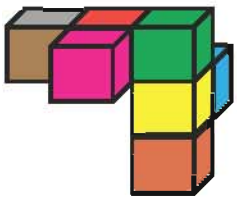		
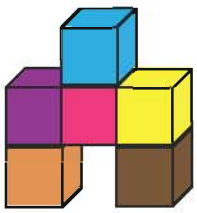		

Work sheet

Choose the correct answer:

1. The three dimensional shape is_____

   i) Square ii) Rectangle iii) Triangle iv) Cuboid

2. A cube has _____ faces.

   i) 4 ii) 6 iii) 8 iv) 10

3. The right view of the object is _____ 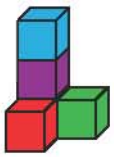

   i) 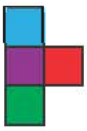 ii) 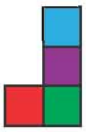 iii) 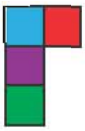 iv) 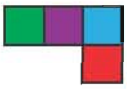

Fun With Maths

1.

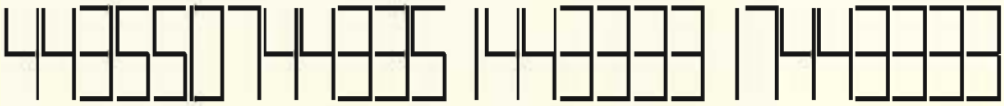

Observe the numbers given below. Find the number pattern and remove them. Give half a turn to your text book and find out the secret message.

2.

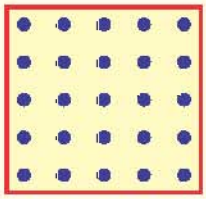

Twenty five dots are arranged in the form of a square as shown in the diagram. Can you connect 12 of these dots with straight lines to form a shape which has 5 dots inside it and 8 dots outside?

2 Numbers and Place Value

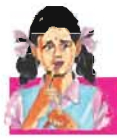

Recall

(1) Answer the following :

i) The greatest two digit number is _____.

ii) The smallest three digit number is _____.

iii) The greatest three digit number is _____.

iv) The smallest four digit number is _____.

v) The greatest four digit number is _____.

(2) Write the number names for the following:

i) 4005 ii) 4732 iii) 5060

iv) 5847 v) 8340 vi) 9400

(3) Write the numerals for the following:

i) Thousand six hundred.

ii) Five thousand and forty two.

iii) Seven thousand nine hundred and eighty six.

iv) Eight thousand nine hundred and thirty.

v) Nine thousand four hundred and eighty.

(4) Give the place value for the coloured digits in the following numbers

i) 5507 ii) 6348 iii) 7540

iv) 8675 v) 9143 vi) 9312

(5) Write the following in expanded notation:

i) 3238 ii) 6520 iii) 8005

iv) 4317 v) 7430 vi) 8502

(6) Write the following in standard form:

i) 2000 + 400 + 20 + 7 = _____.

ii) 3000 + 500 + 60 + 5 = _____.

iii) 5000 + 200 + 8 = _____.

(7) Encircle the greatest number among the following:

i) 429, 536, 209 ii) 6276, 6266, 6267

(8) Encircle the smallest number among the following:

i) 655, 650, 605 ii) 9099, 9909, 9999

(9) Arrange the following numbers in ascending and descending orders.

i) 1771, 6217, 4562, 8392, 5505

ii) 8077, 4212, 1791, 5500, 7508

iii) 4558, 6354, 8392, 7715, 5678

(10) Using the given digits 4, 6, 7 and 8 write the smallest and greatest four digit numbers without repeation of the digits:

Smallest number : _____

Greatest number : _____

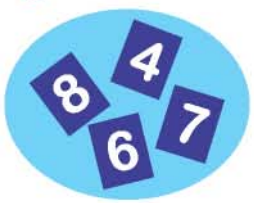

Large Numbers

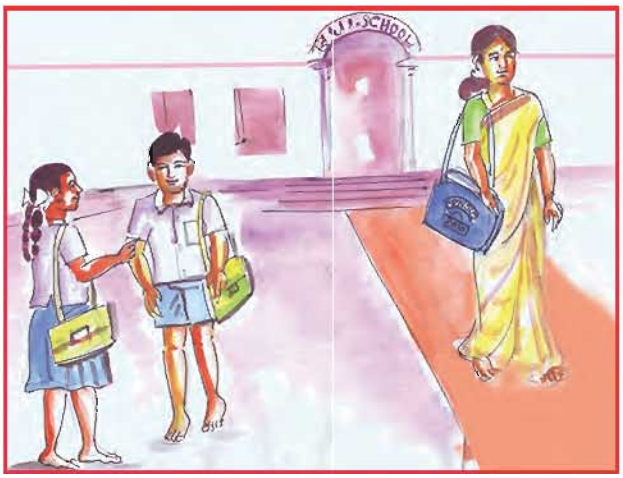

The school bell had rung and then the students came out of their classrooms.

Bama: Where are our teachers going to after the school hours with those blue bags?

Aravind: They have to go from house to house to do the census work assigned to them.

Bama: Why is census done?

Aravind: The headmaster of a school can plan the distribution of benefits given by the Government only if he knows the number of students studying in each class. Similarly, there should be a data of the number of male and female people residing in a locality. The head count of this data is known as census. It is usually a large number.

Bama: Is that so?

Aravind: Yes. For example the rural population of Thiruvannamalai district is a **6** digit number. The total rural and urban population of other districts can be even greater. It can be either a seven digit number or more. To read large numbers, we make use of **'commas'** at appropriate places.

Bama: Thank you Aravind, for the valuable information you have given me.

Last year we learnt that the largest 4 digit number is 9,999.

We shall now study the numbers that come after 9,999.

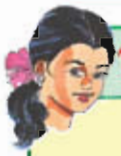

The largest 4 digit number is 9,999	9,999+1	10,000	The smallest 5 digit number
The largest 5 digit number is 99,999	99,999+1	1,00,000	The smallest 6 digit number
The largest 6 digit number is 9,99,999	9,99,999+1	10,00,000	The smallest 7 digit number
The largest 7 digit number is 99,99,999	99,99,999+1	1,00,00,000	The smallest 8 digit number

Try these

Fill up the blanks

1) 10,001 , 10,002 , 10,003 , _____, _____, _____, _____, _____, 10,009 , 10,010.

2) 10,010 , 10,020 , 10,030, 10,040 , _____, _____, _____, _____, _____, 10,100.

3) 10,100 , 10,200 , 10,300, _____, _____, _____, _____, _____, _____, _____.

4) 11,000 , 12,000 , 13,000 , _____, _____, _____, 17,000 , _____, _____, _____.

5) 10,000 , 20,000 , 30,000 , 40,000 , _____, _____, _____, _____, _____, 1,00,000.

6) 10,00,000, 20,00,000, _____, _____, _____,_____, 70,00,000, _____, _____,1,00,00,000.

Try these

Fill up the blanks

1) 99,990 , 99,991 , 99,992 , _____, _____, _____, _____, 99,997 , 99,998 , _____, 1,00,000.

2) 9,99,910 , 9,99,920 , 9,99,930_____, _____, _____, _____, _____, 9,99,990 , 10,00,000.

3) 9,99,100 , 9,99,200 , 9,99,300 , _____, _____, _____, 9,99,700 , 9,99,800 , _____,10,00,000.

4) 99,000 , 99,100 , 99,200 , _____, _____, _____, _____, 99,700 , 99,800 , _____, 1,00,000.

5) 99,91,000 , 99,92,000 , 99,93,000 , _____, _____, _____, _____, 99,98,000 , _____, 1,00,00,000.

Let us know

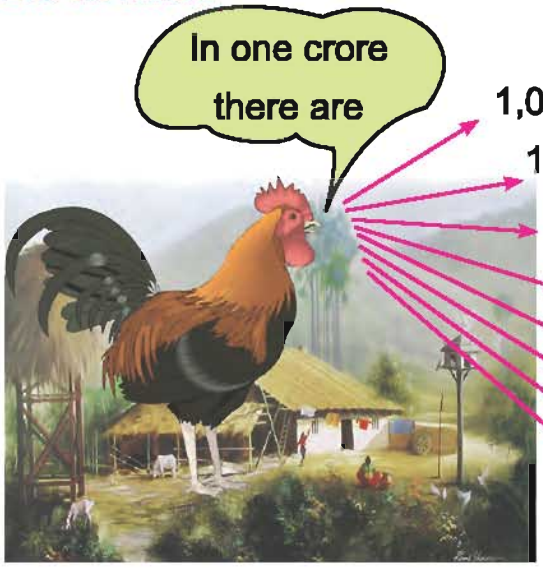

1,00,00,000	Ones
10,00,000	Tens
1,00,000	Hundreds
10,000	Thousands
1,000	Ten Thousands
100	Lakhs
10	Ten Lakhs
1	Crore

Fill in the correct numbers in the following table

	Crore	Ten lakhs	Lakhs	Ten thousand	Thou-sand	Hundred	Tens	Ones
In one crore	1	10	100	1,000	10,000	1,00,000	10,00,000	1,00,00,000
In ten lakhs		1						
In a lakh			1					
In ten thousand				1				
In thousand					1			

Activity

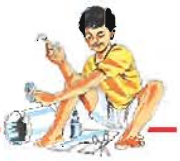

Let us learn to use the Abacus

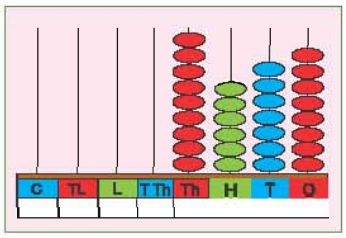

(1) The abacus shows the number 9,678

In words, it is Nine thousand six hundred and seventy eight.

When expanded, it is, : 9 thousands + 6 hundreds + 7 tens + 8 ones

= 9,000+600+70+8

= 9 x 1000 + 6 x 100 + 7 x 10 + 8 x 1.

(2) 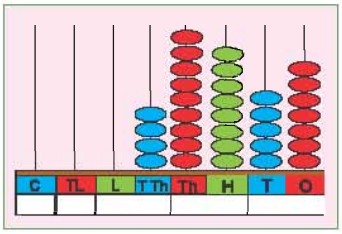

The abacus shows the number 49,857

In words, it is : Forty nine thousand eight hundred and fifty seven.

When expanded, it is,

= 4 ten thousands + 9 thousands + 8 hundreds + 5 tens +7 ones

= 40,000 + _____ + 800 + _____+ 7

= 4 x 10,000 + 9 x 1,000 + 8 x___ + 5 x 10 + 7 x 1

(3)

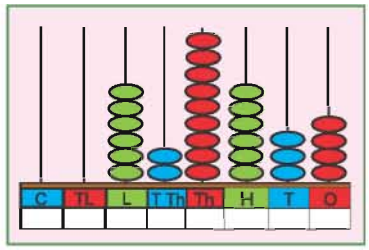

The abacus shows the number 6,29,634.

In words, it is Six lakhs twenty nine _____ six hundred and _____ four

when expanded, it is,

= 6 lakhs + 2ten thousands + 9_____ + 6 hundreds + 3 _____ + 4 ones

= 6,00,000 + 20,000 + ____ + 600 + ___ + 4

= 6 x 1,00,000 + 2 x ____ + 9 x _____ + 6 x 100 + ___ x 10 + _____ x 1

(4)

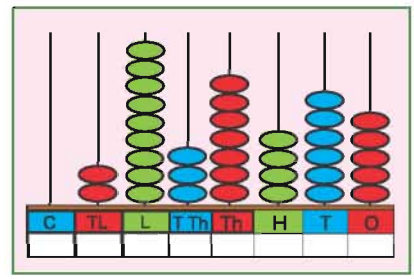

The abacus shows the number 29,37,465.

In words, it is : Twenty nine lakhs thirty seven thousand four hundred and sixty five.

When expanded, it is,

= 2 ten lakhs + 9 _____ + 3 ten thousands + 7 ____ + 4 hundreds + 6 tens + 5 ___

= 20,00,000 + 9,00,000 + _____ + 7,000 +___ 60 + 5

(5)

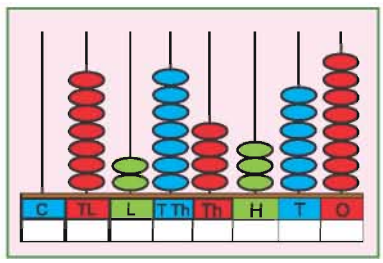

The abacus shows the number _____

In words, it is _____

Expanded form:

= 70,00,000 + 2,00,000 + _____ + 4000 + ____ + _____ + _____

= 7 ten lakhs + _____ + _____ + _____ + _____ + _____ + _____

Practice Time

Draw the abacus and place the beads on it according to the place value for the numbers given below. Write them in words and in expanded notation.

i) 38,205 ii) 7,20,045

iii) 23,47,280 iv) 17,35,488

Fill in the place value table for the following numbers according to the place value.

Place value / Numbers	C	T.L	L	T.Th	Th	H	T	O
	1, 00, 00, 000	10,00,000	1,00,000	10,000	1000	100	10	1
48,769								
7,14,050								
38,29,014		3	8	2	9	0	1	4
19,15,845								
1,00,00,000								

An example to fill up the table for the number 38, 29, 014 is given below. Similarly, fill up the table for the rest of the numbers.

In the number 38,29,014

The place value of 4 is 4 × 1 = 4

The place value of 1 is 1 × 10 = 10

The place value of 0 is 0 × 100 = 0

The place value of 9 is 9 × 1,000 = 9,000

The place value of 2 is 2 × 10,000 = 20,000

The place value of 8 is 8 × 1,00,000 = 8,00,000

The place value of 3 is 3 × 10,00,000 = 30,00,000

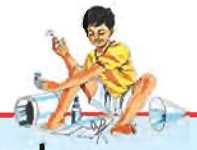

Activity

Write the place value of each digit for the following numbers:

i) 48,769 ii) 7,14,050 iii) 89,05,946

Importance of Commas or periods

Numbers having 5 or more digits can be read quickly and easily by putting them into groups using commas.

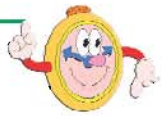

In the place value system, ones, tens, and hundreds form the first group under "ones" period, thousands and ten thousands form second group under "thousands" period, lakhs and ten lakhs form the third group under "lakhs" period and crores and ten crores form the fourth group under "crores" period. Each group is separated by a comma.

i) 78,40,435 ii) 1,23,00,786 iii) 4,58,70,465

Practice Time

(1) Read the following numbers by placing the commas at appropriate periods and write their number names:

i) 247345 ii) 465310 iii) 1946380 iv) 3438375

(2) Use an abacus to show the place value of the given numbers, and write them in words.

i) 59,047 ii) 2,04,854 iii) 3,79,89,750

(3) Write the place value for the red coloured digits in the following numbers.

i) 5,09,521 ii) 6,50,283 iii) 8,88,408 iv) 41,79,001

(4) Write the following numbers in expanded form.

i) 70,635 ii) 40,06,360 iii) 56,08,866 iv) 99,80,623

(5) Write the following in standard notation.

i) 20,000 + 4,000 + 300 + 20 + 5

ii) 30,000 + 7,000 + 200 + 50 + 6

iii) 2,00,000 + 60,000 + 5,000 + 300 + 40

iv) 4,00,000 + 60

Comparison of numbers

We use the symbols >, < and = to compare any two numbers.

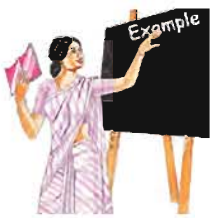

Which is smaller between 35,826 and 9,586?

Number with more number of digits is a larger number and number with a less number of digits is a smaller number.

9,586 < 35,826

4 digits 5 digits

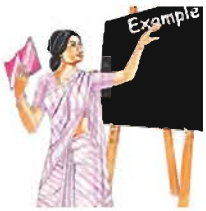

Which is greater between **67,352** and **84,675**?

Here, both the given numbers are five digit number. So, the highest place value is to be compared to find the greater number.

Here, for the given numbers ten thousand is the highest place value. 8 ten thousands is greater than 6 ten thousands.

Hence, **84,675 > 67,352**

We read it as Eighty four thousand six hundred and seventy five **is greater than** Sixty seven thousand three hundred and fifty two.

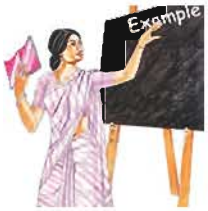

Which is smaller between **63,150** and **61,879**?

Since both the numbers are five digit numbers and the digit in the ten thousands place is equal, the numbers in the thousand's place are to be compared.

When we compare the thousands place, the first number has 3 thousands and the second one has 1 thousand. So the second number is the smaller number.

Hence, **61,879 < 63,150**

We read it as sixty one thousand eight hundred and seventy nine **is less than** sixty three thousand one hundred and fifty. Similarly,

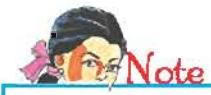

If two numerals contain the same number of digits, we compare them by their left most digit. If the left most digits are also the same, we compare by their next digits from the left and so on.

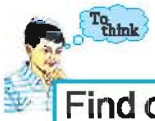

for example, i) 45,679 < 45,789

ii) 50,562 > 50,541

iii) 65,432 < 65,439

Find out which digits are compared in each example.

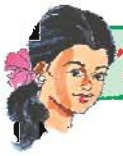

Thus numbers can be compared by

- **Counting the number of digits in the given numbers.**
- **Checking their place value starting from the left to right.**

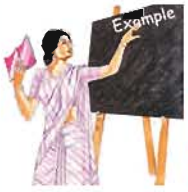

Try these

The pairs of numbers are given below. Compare them by using **<** , **>** and **=** signs.

1)	4,506	☐	56,780	5)	35,703	☐	2,308
2)	18,579	☐	18,579	6)	48,458	☐	46,358
3)	57,939	☐	87,399	7)	76,345	☐	76,396
4)	43,483	☐	44,833	8)	47,346	☐	47,634

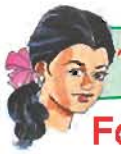

Write the smallest and greatest five digit numbers using the given digits only once.

(1) **3, 7, 9, 5, 2**

Smallest Number 23,579

Greatest Number 97,532

(2) **7, 4, 3, 8, 2**

Smallest Number 23,478

Greatest Number 87,432

Try these

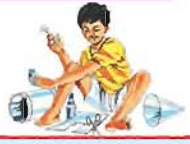

Form the smallest and greatest five digit numbers using the given digits only once.

i) 4, 3, 7, 9, 0	ii) 6, 1, 7, 4, 2
Smallest Number ☐	Smallest Number ☐
Greatest Number ☐	Greatest Number ☐
iii) 9, 4, 6, 3, 1	iv) 4, 5, 9, 8, 7
Smallest Number ☐	Smallest Number ☐
Greatest Number ☐	Greatest Number ☐

Activity

(1)

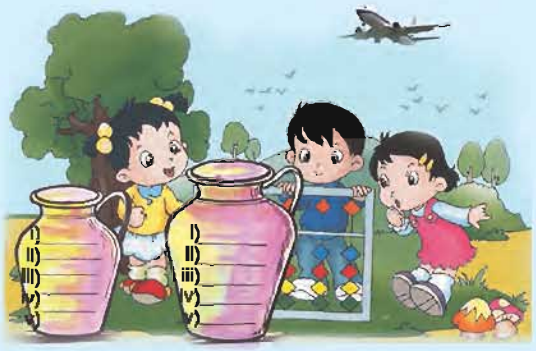

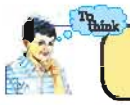

Sort out the greatest and smallest numbers from the list of numbers. Place the smallest numbers in the smaller jar and the greatest numbers in the bigger jar.

i)	45,	7,	50,665
ii)	41,653,	460,	810
iii)	1,235,	22,558,	480
iv)	13,857,	4,790,	865
v)	12,636,	4,170,	8,878

How are the numbers arranged in the two jars?

Ascending and descending order of numbers

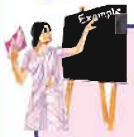

Ascending order of numbers is writing the numbers from the smallest to the greatest.

Arrange the given numbers in ascending order.

387, 4,462, 17,347, 986, 38,432

Ascending order

387, 986, 4,462, 17,347, 38,432

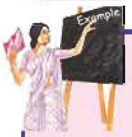

Descending order of numbers is writing the numbers from the greatest to the smallest.

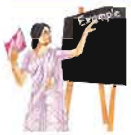

Arrange the given numbers in descending order.

986, 6,421, 14,176, 979, 87,346

Descending order

87,346, 14,176, 6,421, 986, 979

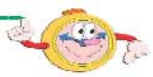

Arrange the given numbers in ascending and descending order. 44,565, 36,735, 37,536, 44,655, 7,400

Ascending order : 7,400 , 36,735 , 37,536 , 44,565 , 44,655

Descending order : 44,655 , 44,565 , 37,536 , 36,735 , 7,400

Practice Time

Arrange the following numbers in the ascending and descending orders.

i) 27,045 , 18,137 , 33,270 , 10,678

ii) 33,198 , 12,384 , 21,765 , 24,250

iii) 52,830 , 41,197 , 64,532 , 47,675

iv) 26,487 , 33,765 , 26,842 , 38,482

3 Four Operations

Addition

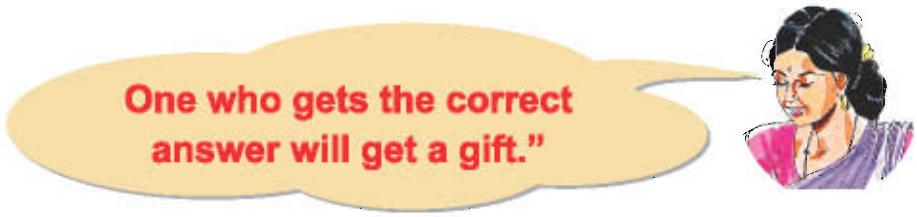

Maths teacher asked the students to solve the following problem. She also announced that,

The students were eagerly waiting for the question.

The teacher said, I bought a cot for ₹ 12,700 , a bureau for ₹ 9,300 and a table for ₹ 2,700. What is the total amount of the things I have bought?

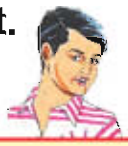

All the students tried to solve the sum. She saw Iniyan and Elango, two students completed the sum ahead of others. She called them to show their note books. Shockingly, they got two different answers.

Check the methods they followed and tell whose answer is correct.

Iniyan

Cost of the cot	=	₹ 12,700
Cost of the bureau	=	₹ 9,300
Cost of the table	= +	₹ 2,700
Total Cost	=	₹ 1,32,700

Elango

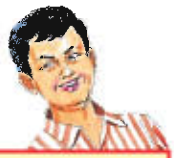

Cost of the cot	=	₹ 12,700
Cost of the bureau	=	₹ 9,300
Cost of the table	= +	₹ 2,700
Total Cost	=	₹ 24,700

Can you understand that, Iniyan did not follow the place value correctly, while writing the numbers. So he went wrong in his calculations. Let us learn how to write numbers using place values.

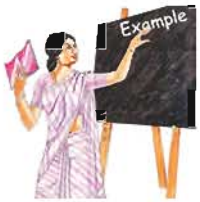

Add the following numbers, by writing them one below the other 64,737 + 3,475 + 22,710 + 276.

TTh	Th	H	T	O		Th	H	T	O		TTh	Th	H	T	O		H	T	O
6	4	7	3	7	+	3	4	7	5	+	2	2	7	1	0	+	2	7	6

	T Th	Th	H	T	O
	1	2	1	1	
	6	4	7	3	7
		3	4	7	5
	2	2	7	1	0
+			2	7	6
	9	1	1	9	8

To add ones

6 + 0 + 5 + 7 = 18 ones

= 1 tens + 8 ones

To add tens

7 + 1 + 7 + 3 = 18 + 1

= 19 tens = 1 hundred + 9 tens

To add hundreds

2 + 7 + 4 + 7 = 20 +1

= 21 H = 2 Th+1 H

To add thousands

2 + 3 + 4 = 9 + 2

= 11 Th = 1 T Th + 1 Th

To add ten thousands

2 + 6 = 8 + 1 = 9 T Th

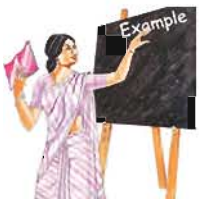

Find the sum of 346 , 64,786 , 9 and 89.

	TTh	Th	H	T	O
		1	2	3	
			3	4	6
	6	4	7	8	6
					9
+				8	9
	6	5	2	3	0

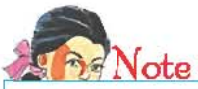

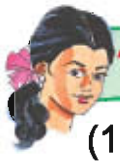

If you leave enough space between the numbers, you can avoid making mistakes, while adding the numbers

Try these

(1) Add the following numbers by writing them one below the other :

i)	18,436 ,	11,705 ,	26,470	and	39,390
ii)	74,786 ,	375 ,	5,450	and	78
iii)	2,465 ,	94,366 ,	376	and	56
iv)	270 ,	46,210 ,	17	and	6,500
v)	7 ,	493 ,	28,786	and	6,405

(2)

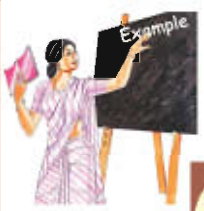

Replace each ♦ by the correct digit in each of the following:

	TTh	Th	H	T	O
		4	9	8	5
		♦	4	3	♦
+		2	♦	2	7
	1	1	0	4	2

	TTh	Th	H	T	O
		5	♦	7	♦
		♦	2	3	4
+		1	0	♦	2
	1	5	8	9	2

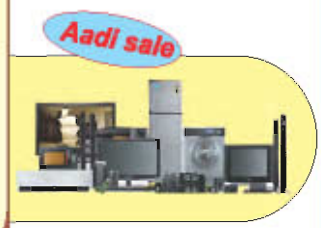

Observe the following price list exhibited in an electric and electronic goods shop.

PRICE LIST

XYZ & Co.

Television (29")	₹	12,750
Home Theatre	₹	7,550
Washing Machine	₹	14,750
Fan	₹	1,800
Electric Cooker (1 L)	₹	850
Electric iron box	₹	570
Torch light	₹	65

No. 10, East Car Street, Coimbatore.

The items purchased by 5 persons are given below:

Shanthi : Television - 1, Fan - 1, Torch light - 1.

Kavya : Home theatre - 1, Electric iron box - 1, Torch light - 1.

Savitha : Fan - 1, Electric cooker - 1, Home Theatre - 1.

Priya : Wahing machine - 1, Torch light - 1, Fan - 1.

Geetha : Television - 1, Torch light - 1, Electric cooker - 1.

Find the total value of things bought by Shanthi.

Shanthi bought,

Cost of Television	=	₹ 12,750
Cost of Fan	=	₹ 1,800
Cost of Torch light	= +	₹ 65
Total value of things	=	₹ 14,615

Total value of things bought by Shanthi = ₹ 14,615

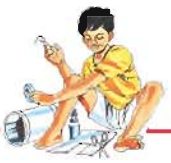

Activity

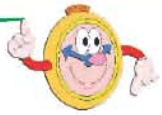

From the above table, find out the total value of the things bought by Kavya, Savitha, Priya and Geetha.

Practice Time

(1)

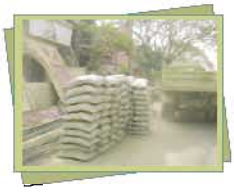

The rough estimation of cement needed to construct a house is as follows:-

For construction	- 1,150	bags of cement
For laying concrete	- 850	bags of cement
For plastering the walls	- 98	bags of cement

What is the total number of cement bags required to construct a house ?

(2)

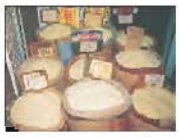

A family spent ₹ 3,500 monthly for grocery, ₹ 1,200 for milk, ₹ 4,800 for rent and electricity, and ₹ 950 for other expenses. Find the total expenditure of the family in the month?

(3) A Municipality collects ₹ 8,430 as water tax, ₹ 9,890 as professional tax, ₹ 1,480 as entertainment tax and ₹ 2,740 as service tax. What is the total amount collected by the municipality?

(4)

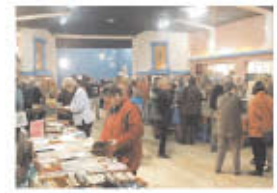

In an exhibition, the amount collected from the sale of books, Electronic items, Textiles, Household items are ₹ 1,700 , ₹ 18,585 , ₹ 9,200 and ₹ 22,000 respectively. What is the total amount collected in the exhibition?

Subtraction

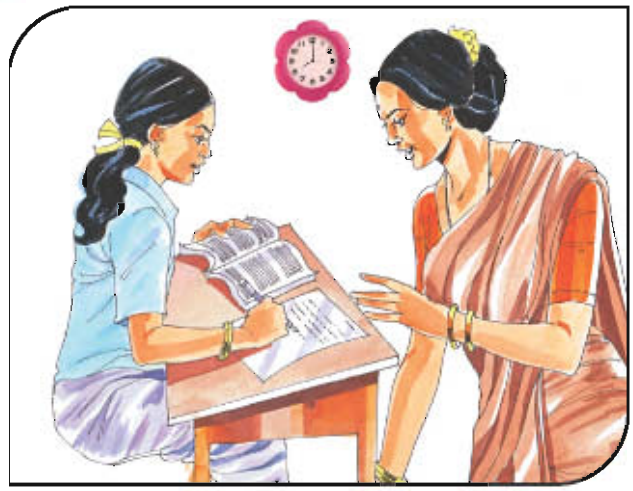

"Why have you not completed your homework still?" asked Sarala's mother.

"Mother, I am not able to complete one particular problem", replied Sarala.

Mother had a glance of Sarala's problem.

27632 – 8267 = ?

The mother saw, how she has written the numbers one below the other. She explained her daughter the mistake committed by her.

```
  2 7 6 3 2
– 8 2 6 7
-----------

-----------
```

Now you would have understood why Sarala was not able to get the correct answer.

Can you correct Sarala's mistake yourselves? Do you need help to solve the problem?

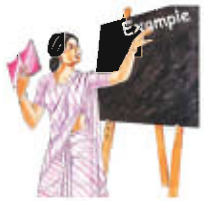

Subtract the following numbers, by writing them one below the other 27,632 – 8,267.

T Th	Th	H	T	O		Th	H	T	O
2	7	6	3	2	–	8	2	6	7

	T Th	Th	H	T	O
				12	
	1	17	5	~~2~~	12
	~~2~~	~~7~~	~~6~~	~~3~~	~~2~~
–		8	2	6	7
	1	9	3	6	5

To subtract ones

Since 2 is smaller than 7, convert 1 ten from 3 and then regroup into ones (10 + 2 = 12). Hence 12 – 7 = 5

To subtract tens

Since 2 is smaller than 6, convert 1 hundred from 6 and then regroup into tens. 12 – 6 = 6

To subtract hundreds

Subtract 2 hundreds from 5 hundreds. 5 – 2 = 3

To subtract thousands

Since 7 is smaller than 8, convert 1 ten thousand from 2 and then regroup into thousand. 17 – 8 = 9

To subtract ten thousands

1 – 0 = 1

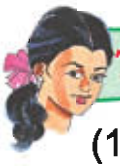

Try these

(1) Subtract the following

i) 76,236 – 987 ii) 9,827 – 992

iii) 60,006 – 27,822 iv) 98,765 – 7,988

(2) Subtract 58,600 from 69,848.

(3) Find the difference between 6,589 and 74,569.

(4) How much 75,000 is more than 23,569?

(5) What should be added to 5,600 to get 90,000.

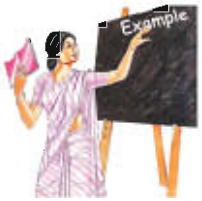

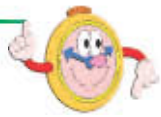

In a cement factory 63,665 bags of cement are produced in a year. Among them 52,980 bags are sold. Find the number of cement bags unsold.

		Tth	Th	H	T	O
				15		
			2	~~5~~	16	
Number of cement bags produced	=	6	~~3~~	~~6~~	~~6~~	5
Number of bags sold	=	− 5	2	9	8	0
Number of bags unsold		1	0	6	8	5

Number of cement bags unsold = 10,685

Practice Time

(1) Find the difference between the largest five digit number and smallest six digit number.

(2) The cost of a motorbike is ₹ 45,800. If the cost of a bicycle is ₹ 42,910 less than the cost of a motor bike, find the cost of the bicycle.

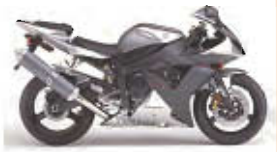

(3) Arivazhagan deposited his monthly income of ₹ 26,000 in a bank. He withdrew ₹ 7600 from the bank once and ₹ 12,400 from the bank second time to meet his family expenditure. Calculate the balance amount left in his account?

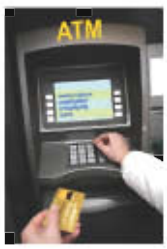

(4) In a flower show 35,000 flowers were used for decoration. After 3 days 1,314 flowers were removed and the remaining flowers were used to make a new model of decoration. How many flowers were used for making the new model?

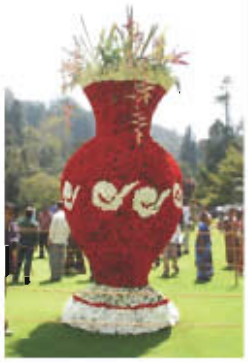

(5) In a town bus, ₹27,432 was collected in the first week and ₹16,758 was collected in the second week. By how much was the collection amount less in the second week compared to that of the first week?

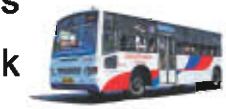

(6) Replace each * by the correct digit in each of the following

i)

	Tth	Th	H	T	O
	4	6	3	5	7
−	*	*	*	*	*
	2	1	2	1	3

ii)

	Tth	Th	H	T	O
	*	6	4	3	*
−	4	*	7	*	9
	3	2	*	2	1

Multiplication

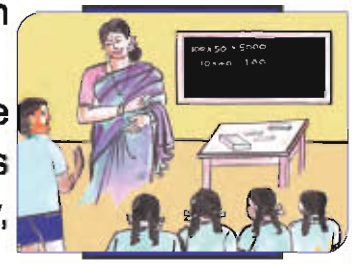

Bharani has done a multiplication problem in the class. Eventhough he had completed the problem, he had a doubt about the method he followed to solve the problem. He clarified it with his friend. He too was unable to clear his doubt. Finally, their maths teacher cleared their doubt.

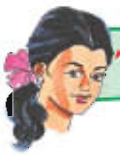

Bharani's way of solving the multiplication problem:

```
      6 5 8 × 4 6
    3 9 4 8
  + 2 6 3 2
    3 0 2 6 8
```

When 658 is multiplied by 4, the product is written from tens place. They wanted the explanation for this.

Explanation 1

		H	T	O
		6	5	8
	×		4	6
	3	9	4	8
+ 2	6	3	2	0
3	0	2	6	8

658 × 6 ones = 658 × 6 = 3948

658 × 4 tens = 658 × 40 = 26320

Explanation 2

			H	T	O
			6	5	8
		×		4	6
		3	9	4	8
+	2	6	3	2	
	3	0	2	6	8

658 × 6 ones

O O
8 × 6 = 48 ones
T O
5 × 6 = 30 tens
H O
6 × 6 = 36 hundreds

658 × 4 tens

O T
8 × 4 = 32 tens
T T
5 × 4 = 20 hundreds
H T
6 × 4 = 24 thousands

Write all the values, according to place value and add them

In the multiplier 46, the place value of 4 is tens. Hence, the product should be written from the tens place instead of ones place.

Thus, the teacher cleared Bharani's doubt.

Try these

Multiply the following numbers

(1) 9,500 × 2 (2) 7,426 × 39

(3) 9,427 × 67 (4) 8,085 × 94

(5) 9,707 × 52 (6) 354 × 256

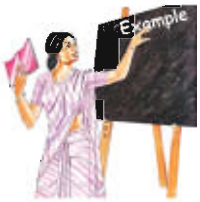

In a students hostel, the amount spent for the students per day is ₹ 350. Calculate the amount spent for 30 days.

Amount spent for one day = ₹ 350

Amount spent for 30 days = ₹ 350 × 30

₹ 10,500

Thus, ₹ 10,500 is the amount spent for 30 days in a student's hostel.

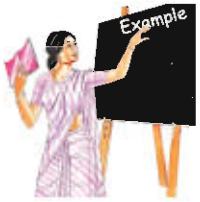

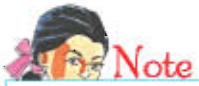

If the number of tickets sold in a circus on one day is 126, find the number of tickets sold for 16 days.

To find the product of 126 and 16.

$$126 \times 10 = 1{,}260$$
$$126 \times 6 = + \quad 756$$
$$2{,}016$$

Thus, 2,016 tickets were sold for 16 days.

The multiplier 16 can be split as (10 + 6) Hence first find the product of 126 × 10 and 126 × 6 and then add both of them.

Note

If a multiplier has a number followed by zeros, multiply the number and then add the number of zeros to the right of the answer.

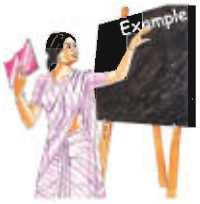

The cost of a ceiling fan is ₹ 735. Find the cost of 125 ceiling fans?

The price of 1 ceiling fan = ₹ 735

The price of 125 ceiling fans = ₹ 735 × 125

$$\begin{array}{r} 735 \times 125 \\ \hline 3675 \\ 14700 \\ 73500 \\ \hline 91875 \\ \hline \end{array}$$

735 × 5 = 3675
735 × 20 = 14700
735 × 100 = 73500

Thus, cost of 125 ceiling fans is ₹ 91,875.

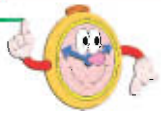

Another Method of multiplying 735 and 125.

		MULTIPLIER			
	Place value	1H (100)	2T (20)	5 O (5)	Total
MULTIPLICANT	7 H (700)	70,000	14,000	3,500	87,500
	3 T (30)	3,000	600	150	3,750
	5 O (5)	500	100	25	625
	Total	73,500	14,700	3,675	91,875

Practice Time

(1)

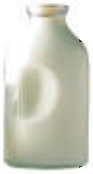

If the cost of 1 litre milk is ₹ 22, find the cost of 20 litre of milk?

(2)

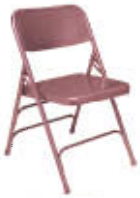

The cost of a folding chair is ₹ 182. Calculate the cost of 25 folding chairs?

(3)

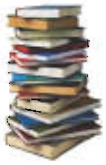

The price of a book ₹ 250. What is the amount needed to buy 40 such books?

(4)

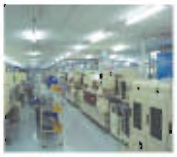

A factory produces 285 PVC pipes in a day. How many PVC pipes will it produce in a year, if the factory has 293 working days in the year?

(5) A carton can hold 144 apples. 675 cartons of apples were brought to a market on a day. Find the total number of apples brought to the market on the day?

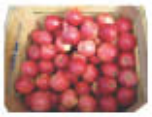

Activity

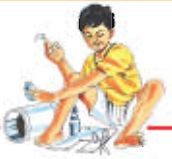

Magic Square

Fill up the boxes with the numbers from 46 to 54.The numbers should be filled in such a way that the sum in both rows and columns should be 150.

		49
46		
	52	47

Complete this magic square with numbers from 21 to 29. The sum of both horizontal and vertical boxes should be 75.

21		

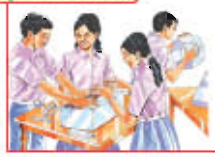

Group Activity

Make some more magic squares with your friends.

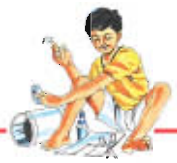

Activity

Read the following five statements and choose the appropriate question from the list given for each statement and put a tick (✓) mark against the correct one.

(1)

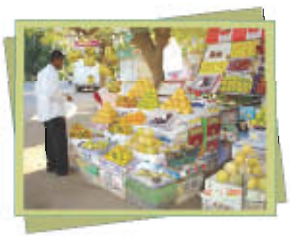

A fruit – seller has 50 boxes with 38 fruits in each box.

i) How much of money, he might have spent to buy all the fruits?

ii) How many fruits does the fruit seller have?

iii) What is the selling price of each fruit?

(2) Revathi and Anu bought books for ₹ 47 and ₹ 43 respectively. They gave ₹ 100 to the shop keeper.

i) What is the total number of books in the shop?

ii) What is the balance money given by the shopkeeper?

iii) Does the book-shop have enough stock?

(3)

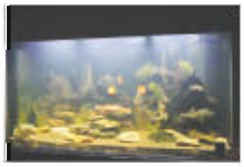

In an Aquarium, there are 15 fish tanks. Each fish tank has got 20 varieties of fishes.

i) In the Aquarium, how many varieties of fishes are there?

ii) How many varieties of fishes were sent to other places?

iii) How many persons were there in the Aquarium?

(4)

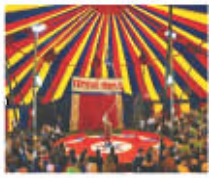

A circus group has 176 members. They stayed in tents, with 8 persons in each tent.

i) How many persons saw the circus?

ii) How many tents were made for the circus group?

iii) How many persons left the circus group?

(5) The shopkeeper has 144 eggs. He puts them in egg trays. Each tray has 12 eggs.

i) How many more eggs will he need?

ii) How many fresh eggs does he sell?

iii) How many egg trays does he need?

Division

Dhivya's Aunty with her 3 daughters Varsha, Reshma and Priya has come from Delhi to Dhivya's house for Dasara holidays.

Divya's brother Kumar had a doubt in the division of numbers. He clarified his doubt from his sister and cousins. All of them tried the sum separately.

The sum is 7692 ÷ 6

Priya solved by the following method

7692 = 7000+600+90+2
= 6000+1000+600+90+2
= 6000+1600+90+2
= 6000+1200+400+90+2
= 6000+1200+490+2
= 6000+1200+480+10+2
= 6000 +1200+480+12

Let us share 7692 equally among 6 persons.

7692 ÷ 6 = (6000 ÷ 6)+(1200 ÷ 6)
+ (480 ÷ 6)+(12 ÷ 6)
= 1000+200+80+2

So, the share of each person is 1282.

Varsha solved by this method

7692 = 7Th+6H+9T+2O
= 6Th +1Th+6H+9T+2O
= 6Th+16H+9T+2O
= 6Th+12H+4H+9T+2O
= 6Th+12H+49T+2O
= 6Th+12H+48T+12O

Let us share 7692 equally among 6 persons

7692 ÷ 6 = (6Th ÷ 6)+(12H ÷6)
+ (48T ÷6)+ (12O÷6)
= 1Th+2H+8T+2O
= 1282

So, the share of each person is 1282.

Reshma solved by the following method. Let us share 7692 equally among 6 persons.

500 + 500 + 200 + 80 + 2

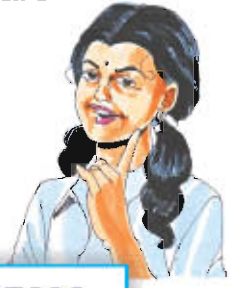

6	7692
	3000
	4692
	3000
	1692
	1200
	492
	480
	12
	12
	0

Dividend	=	7692
Divisor	=	6
Quotient	=	1282
Remainder	=	0

Mathematics

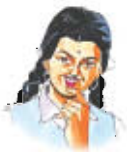

Divya solved by this method.

Let us share 7692 equally among 6 persons.

Equal Share

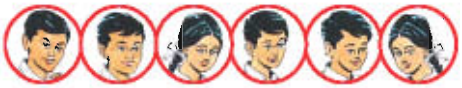

7 Th

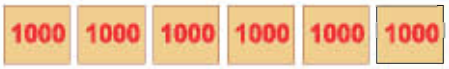

Let us change 1000 into 10 hundreds

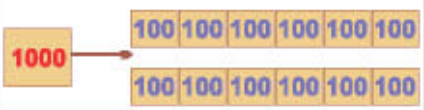

10 H + 6 H

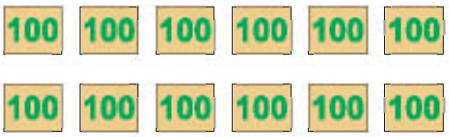

Let us change 400 into 40 tens

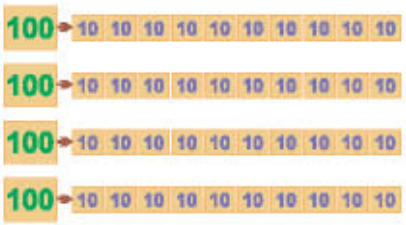

40 T + 9 T

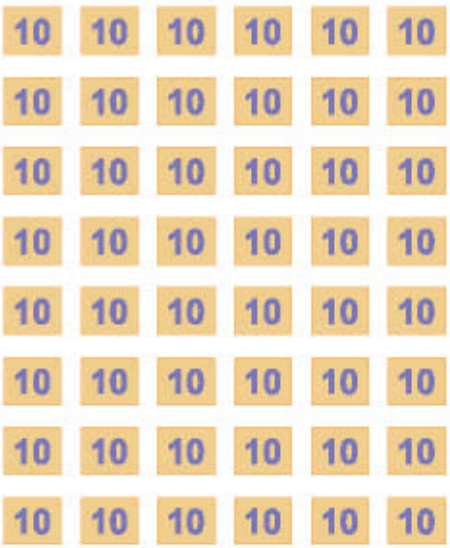

Let us change 10 into 10 ones

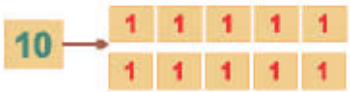

10 O + 2 O

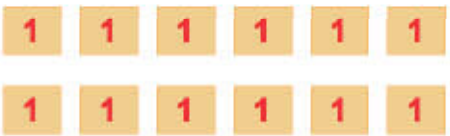

Share of each person is 1282

Quotient = 1282

Remainder = 0

All the four got the same answer irrespective of their different methods.

Let us follow the steps for solving division problems.

Step 1

Seven thousands can be split as 1 group of 6 thousands. So, 7 ÷ 6 = 1 thousand, remainder 1.

```
      1
     Th H T O
  6 | 7 6 9 2
    | 6
    | 1
```

Step 2

Bring down the 6 from the hundreds place and write next to '1'. 16 hundreds split into 2 groups of 6 hundreds. So, 16 ÷ 6 = 2 hundred, remainder 4.

```
      1 2
     Th H T O
  6 | 7 6 9 2
    | 6 ↓
    | 1 6
    | 1 2
    |   4
```

Step 3

Bring down the '9' from the tens place and write next to '4'. 49 tens can be split into 8 groups of 6 tens. So, 49 ÷ 6 = 8 tens, remainder = 1.

```
      1 2 8
     Th H T O
  6 | 7 6 9 2
    | 6     |
    | 1 6   |
    | 1 2 ↓
    |   4 9
    |   4 8
    |     1
```

Step 4

Bring down the '2' from the ones place and write next to '1'. 12 ones can be split into 2 groups of 6 ones. So, 12 ÷ 6 = 2 ones remainder = 0.

```
      1 2 8 2
     Th H T O
  6 | 7 6 9 2
    | 6       |
    | 1 6     |
    | 1 2     |
    |   4 9   |
    |   4 8 ↓
    |     1 2
    |     1 2
    |       0
```

Therefore, 7692 ÷ 6 = 1282, Remainder = 0.

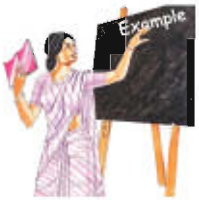

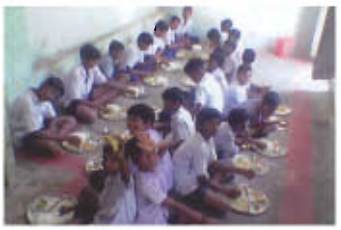

In a student's hostel, the amount spent in a week for food was ₹ 4,809. Find the amount spent for a day.

Amount spent for 7 days = ₹ 4,809
Amount spent for a day = ₹ 4,809 ÷ 7

Divide 4,809 by 7.

Step 1

Can you split 4 thousands into groups of 7 thousands? No.
But 48 hundreds can be further split into 6 groups of 7 hundreds.
So, 48 ÷ 7 = 6, Remainder is 6 hundreds.

```
     Th H T O
     0 6
7 | 4 8 0 9
    4 2
      6
```

Step 2

Bring down the '0' from the tens place and write next to '6', split 60 tens as 8 groups of 7 tens.
So, 60 ÷ 7 = 8, Remainder is 4 tens.

```
     Th H T O
     0 6 8
7 | 4 8 0 9
    4 2 ↓
      6 0
      5 6
        4
```

Step 3

Bring down the '9' from the ones place and write next to 4, 49 ones can be split as 7 groups of 7 ones.
So, 49 ÷ 7 = 7, Remainder is 0.

```
     Th H T O
     0 6 8 7
7 | 4 8 0 9
    4 2
      6 0
      5 6 ↓
        4 9
        4 9
          0
```

Hence, money spent for one day = ₹ 687.

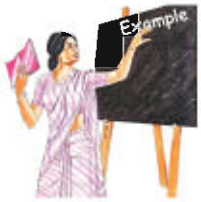

In a factory, the price of 36 bags of poultry food is ₹ 3024. Find the cost of 1 bag?

Cost of 36 bags of poultry food = ₹ 3024
Cost of 1 bag of poultry food = ₹ 3024 ÷ 36

Divide 3,024 by 36.

Step 1

Can you split 3 thousands into groups of 36 thousands? No.

Can you split 30 hundreds into groups of 36 hundreds? No.

so 302 tens can be split as 8 groups of 36 tens.

7 × 36 = 252

8 × 36 = 288

9 × 36 = 324

302 ÷ 36 = 8 tens and remainder is 14.

	Th	H	T	O
	0	0	8	
36	3	0	2	4
	2	8	8	
			1	4

Step 2

Bring down the 4 from the ones place and write next to 14.

144 ones can be split as 4 groups of 36 ones.

3 × 36 = 108

4 × 36 = 144

5 × 36 = 180

144 ÷ 36 = 4 ones and remainder is 0.

	Th	H	T	O
	0	0	8	4
36	3	0	2	4
	2	8	8	
		1	4	4
		1	4	4
				0

Hence, the cost of 1 bag of poultry food is ₹ 84

Practice Time

(1) Divide and find out quotient and remainder for the following sums.

i) 6,005 ÷ 5 ii) 3264 ÷ 3

iii) 5,697 ÷ 9 iv) 9,450 ÷ 30

v) 5,150 ÷ 25 vi) 6,490 ÷ 55

(2)

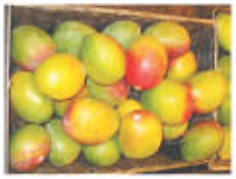

If you arrange 3,375 mangoes in 75 baskets, find the number of mangoes arranged in one basket?

(3)

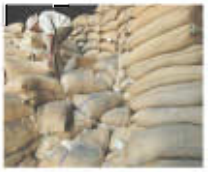

In a fair price shop, the amount of rice sold for 50 days is 13,500kg. Find the rice sold for 1 day? (in Kg)

(4)

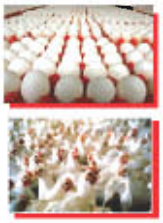

In a farm, the number of eggs collected in June is 19,500. How many eggs were collected on each day in the month of June ?

(5)

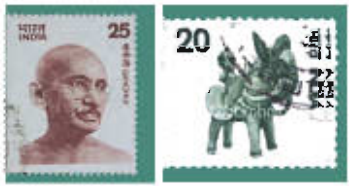

In a post office, stamps worth ₹ 12,750 were sold in 10 days. Calculate the amount of stamps sold for a day?

(6)

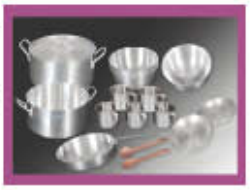

If a company manufactures 13,365 utensils in 27 days, find out the number of utensils manufactured in a day.

Work Sheet

Answer the following.

(1) The five digit number is _____

i) Ten thousand ii) Thousand forty

iii) Hundred iv) Ten

(2) The numeral for "six lakhs fifty thousand and forty" is _____.

i) 65,040 ii) 6,50,040

iii) 6,50,400 iv) 654

(3) The number name of 6,54,302 is _____.

i) Six lakhs fifty four thousand three hundred and two.

ii) Sixty five thousand four hundred thirty two.

iii) Sixty lakh fifty four thousand three hundred two.

iv) Sixty five lakh four thousand thirty two.

(4) The place value of 7 in 76,543 is _____.

i) 7 ii) 70

iii) 70,000 iv) 7,000

(5) 54,302 is equal to _____.

i) 5 + 4 + 3 + 0 + 2

ii) 5,000 + 400 + 30 + 2

iii) 50,000 + 4,000 + 300 + 2

iv) 5,000 + 4,000 + 30 + 2

(6) The difference between place value of two 6's in 96,160 is _____.

i) 0 ii) 994 iii) 5,940 iv) 6,000

(7) Form the greatest 5 digit number by using the digits 2,9,5,4 and 6 is _____.

i) 24,569 ii) 96,542

Iii) 92,456 iv) 95,624

(8) Which is correct ?

i) 49,505 is less than 49,550.

ii) 49,550 is less than 45,950.

iii) 45,960 is less than 40,965.

iv) 45,906 is less than 45,609.

(9) Which is the greatest number?

i) 5,405 ii) 4,505

iii) 5,054 iv) 5,504

(10) In the numeral 75,432, the digits 5 and 3 are interchanged to get new number. Find the difference between the new number and the given numeral is _____

i) 1,980 ii) 9,990

iii) 990 iv) 1,890

(11) The difference between the greatest 6 digit and smallest 5 digit number is _____.

i) 89,999 ii) 9,89,999

iii) 10,000 iv) 1,00,999

(12) The product of 405 and 40 is _____.

i) 445 ii) 16,200

Iii) 1,620 iv) 1,800

(13) If, 7427 is divided by 7 then the quotient is _____.

i) 161 ii) 1,061

iii) 1,006 iv) 1,001

4 Capacity

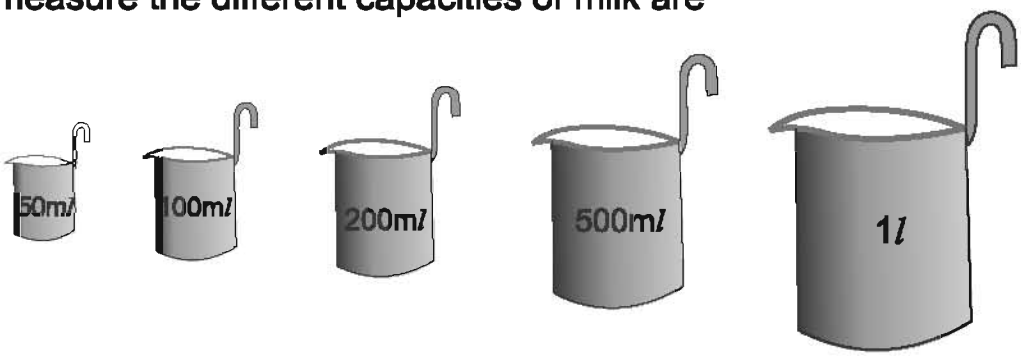

Ramu helps his father in a milk depot.The vessels used by him to measure the different capacities of milk are

Even though Ramu knows that the 1 litre (*l*)vessel is bigger than the 500 millilitres (*ml*) vessel, he wants to find the relationship between the two. He poured milk from the jar into the 500 *ml* measuring vessel till it read 500*ml*. He then poured it into the 1*l* vessel. He noticed that it was not full.

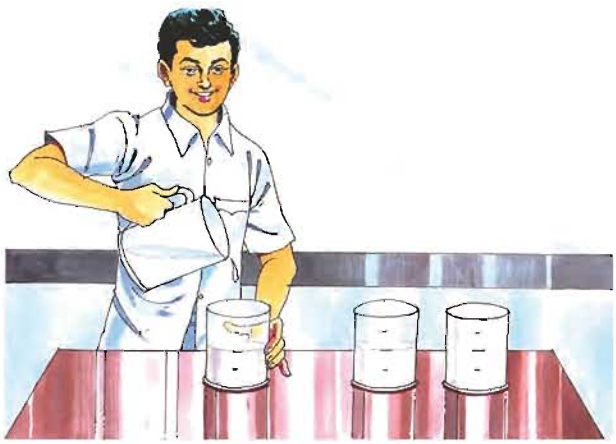

So, he poured one more vessel of 500*ml* milk into the 1*l* vessel.He found that the level of milk in the vessel reached the 1*l* mark. From this, we observe that 1*l*=500 *ml* +500 *ml* =1000 *ml*

1*l*=1000 *ml*

Try to do the above activity with water using 200*ml*, 100*ml* vessels and compare their quantities.

Conversion of litres into millilitres & millilitres into litres

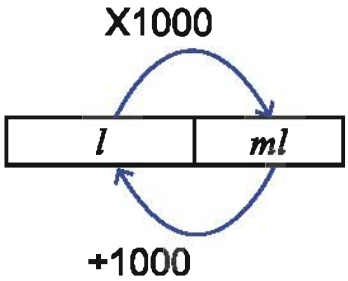

Conversion of litres into millilitres

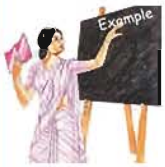

To convert litres into millilitres, multiply litres by 1000

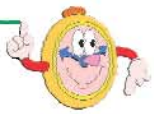

Convert 2 litres into millilitres

$2\,l = 2 \times 1000 = 2000\,ml$

Practice Time

Complete the table.

Litre (l)	1	2	3	4	5	6	7	8	9
Millilitre (ml)	1000	2000	3000	4000					

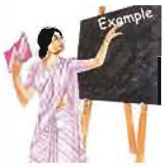

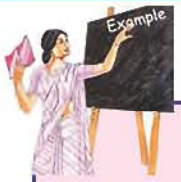

Convert 2 l 250 ml intomillilitres

$2\,l\,250\,ml = 2\,l + 250\,ml$

$= (2 \times 1000)\,ml + 250\,ml$

$= 2000\,ml + 250\,ml$

$= 2250\,ml$

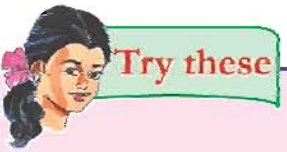

Convert 5 *l* 50 *ml* into millilitres

5 *l* 50 *ml* = 5 *l* + 50 *ml*

= (5X1000) *ml* + 50 *ml*

= 5000 *ml* + 50 *ml*

= 5050 *ml*

Convert the following values into millilitres

i)	3 *l*	ii)	1 *l* 500 *ml*
iii)	8 *l*	iv)	6 *l* 200 *ml*
v)	10 *l*	vi)	7 *l* 50 *ml*
vii)	25 *l*	viii)	9 *l* 100 *ml*

Conversion of millilitres into litres

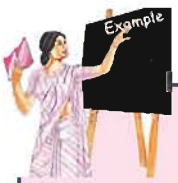

To convert millilitres into litres divide millilitres by 1000

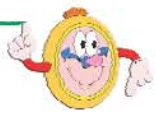

Convert 3000 *ml* into *l*

3000 *ml* = 3000 ' 1000

= 3 *l*

Practice Time

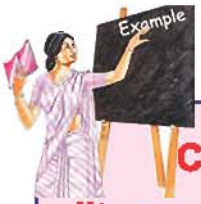

Complete the table.

ml	1000	2000	3000	4000	5000	6000	7000	8000	9000
l	1	2	3	4					

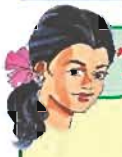

Convert 3150*ml* into litres and millilitres.

3150 *ml*=3000 *ml*+150 *ml*

=(3000 ÷1000) *l*+150 *ml*

=3*l* 150*ml*

Convert 4500*ml* into litres and millilitres.

4500*ml*=4000 *ml* +500 *ml*

=(4000 ÷1000) *l*+500 *ml*

=4 *l*500 *ml*

Try these

Convert the following into litres and millilitres

i) 3500 *ml* ii) 4150 *ml* iii) 5500 *ml*

iv) 6200 *ml* v) 9050 *ml* vi) 9250 *ml*

Addition

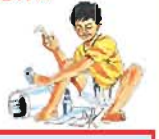

Meera, Geetha and Priya went to a shop and bought the following things and made a list of them.

Name	Items			
	Milk	Coconut oil	Groundnut oil	Sunflower oil
Meera	2*l* 500 *ml*	500*ml*	3*l* 250 *ml*	2*l*
Geetha	1*l* 500 *ml*	2 *l*	1 *l*	500*ml*
Priya	500*ml*	500*ml*	1*l* 500 *ml*	1*l*

From the above list, let us calculate how much of milk was bought by all of them.

		l	*ml*
Milk bought by Meera	=	2	500
Milk bought by Geetha	=	1	500
Milk bought by Priya	= +	0	500
		3	1500

Arrange the given values against *l* and *ml* and then add them.

3*l* 1500*ml* = 3*l* + (1500*ml* ÷ 1000) = 3*l* + (1*l* 500*ml*) = 4*l* 500*ml*

Therefore, the quantity of milk bought by all of them = 4*l* 500*ml*

Activity

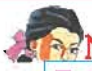

From the table given, find out how many litres of coconut oil, groundnut oil and sunflower oil, they bought?

Note

To teacher: Similarly, more statement sums can be assigned to students for practice.

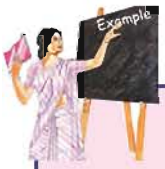

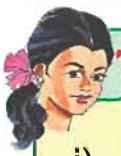

Add 12*l* 250*ml* and 34*l* 800*ml*

	l	*ml*
	1	
	12	250
+	34	800
	47	050

Add the millilitres.
250 *ml* + 800 *ml* = 1050 *ml*.
Convert it into litres and millilitres.
1050 *ml* = 1 *l* 050 *ml*.
Add the litres
1 + 12 + 34 = 47*l*.

Try these

Add the following

i) 3*l* 250 *ml*, 6*l* 150 *ml*
ii) 7*l* 850 *ml*, 9*l* 300 *ml*
iii) 5*l* 550 *ml*, 3*l* 300 *ml*
iv) 85*l* 450 *ml* and 70*l* 350 *ml*
v) 20*l* 500 *ml* and 35*l* 600 *ml*
vi) 45*l* 600 *ml* and 20*l* 500 *ml*

Subtraction

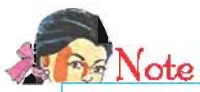

A barrel can hold 40 *l* of water and a bucket can hold 5 *l* of water. Jean filled the whole barrel with water. She then took one bucket full of water from the barrel for watering the plants. Can you tell how much of water is left in the barrel?

Capacity of the barrel	=	40*l*
Quantity of water used for the plants	=	– 5*l*
Quantity of water left in the barrel	=	35*l*

Therefore, 35 *l* of water is left in the barrel.

Note

To teacher: Similarly, more statement sums can be assigned to students for practice.

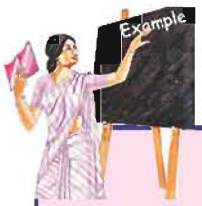

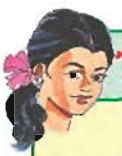

Subtract 56*l* 350*ml* from 75*l* 200*ml*

	l	*ml*
	74	1200
	~~75~~	~~200~~
–	56	350
	18	850

To subtract 350ml from 200ml, convert 1*l* into *ml* and add with *ml*.

75*l* – 1*l* = 74*l*

1000*ml* + 200*ml* = 1200*ml*

1200*ml* – 350*ml* = 850*ml*

Subtract 56*l* from 74*l*

74*l* – 56*l* = 18*l*

Try these

Subtract the following

i) 5*l* 250*ml* -2*l* 150*ml*

ii) 9*l* 200*ml* -3*l* 150*ml*

iii) 9*l* 500*ml*- 7*l* 600*ml*

iv) 14*l* 150*ml* from 17*l* 450*ml*

v) 34*l* 400*ml* from 84*l* 600*ml*

vi) 32*l* 800*ml* from 55*l* 750*ml*

Multiplication

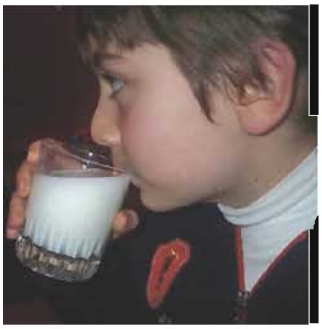

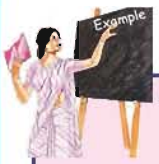

John drinks a glass of milk daily both in the morning and evening. The glass can hold 200*ml* of milk. Find out the quantity of milk he drinks per day.

Capacity of the cup	=	200 *ml*
Number of cups he drinks	=	× 2
Quantity of milk he drinks per day	=	400*ml*

Therefore,he drinks 400 *ml* per day.

Multiply 3 *l* 150 *ml* by 4

l	*ml*
3	150
×	4
12*l*	600 *ml*

	l	*ml*
150*ml* x 4 =		600
3*l* x 4 =	12	
	12	600

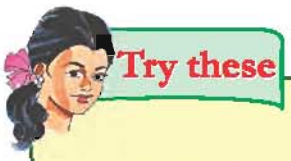

Multiply 48 *l* 200 *ml* by7

l	*ml*
1	
48	200
×	7
337*l*	400 *ml*

	l	*ml*
200 *ml* x 7 =	1	400
48*l* x 7 =	336	
	337	400

Try these

Multiply the following

i) 7*l* 350*ml* by 2 ii) 55*l* 400*ml* by 5 iii) 35*l* 300*ml* by 6

iv) 8*l* 400*ml* by 7 v) 9*l* 500*ml* by 8 vi) 18*l* 200*ml* by 9

Division

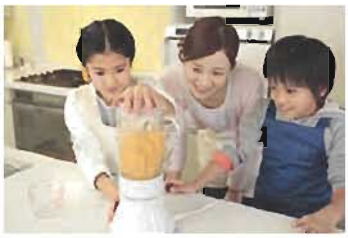

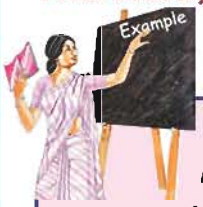

Mrs. Lakshmi prepared 400 *ml* of fruit juice for her children. She shared the juice equally between the two. How much of juice did each one get?

Quantity of juice mother prepared = 400*ml*

Number of children = 2

Quantity of juice each one got = 400 ÷ 2

= 200*ml*

```
   200
2)400
 - 400
   00
    0
    0
    0
    0
    0
```

Therefore, each one got 200*ml* of juice.

Divide 4*l* 640*ml* by 4

```
      l    ml
      1   160
4)4   6 4 0
 - 4
   0 6
   - 4
     24
   - 24
     000
       0
       0
```

4*l* 640*ml* ÷ 4 = 1*l* 160*ml*

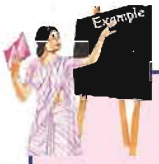

Divide 64*l* 320*ml* by 8

```
      l    ml
      8   040
8)64  3 2 0
 - 64
   0 3 2
   - 3 2
     000
       0
       0
```

64*l* 320*ml* ÷ 8 = 8*l* 040*ml*

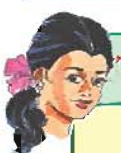

Divide 74*l* 440*ml* by 8

$$\begin{array}{r} 9 \\ 8\overline{)74} \\ 72 \\ \hline 2 \end{array}$$

Step1: Divide 74*l* ÷ 8 = 9*l*, Remainder 2 litres.

We know that 1*l* = 1000 *ml*

Therefore 2*l* = 2000*ml*

Step2: Add 2000 *ml* and 440 *ml*, now we get 2440*ml*

Step3: Divide 2440*ml* by 8.

Now we get 305*ml*

$$\begin{array}{r} 305 \\ 8\overline{)2440} \\ -24 \\ \hline 04 \\ 0 \\ \hline 40 \\ -40 \\ \hline 00 \end{array}$$

Hence, the answer is 9*l* 305*ml*

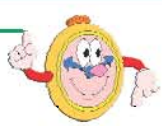

Try these

Divide the following

i) 36*l* 480*ml* ÷ 6 ii) 21*l* 420 *ml* ÷ 7 iii) 40*l* 720 *ml* ÷ 8

iv) 81*l* 540 *ml* ÷ 9 v) 42*l* 980 *ml* ÷ 14 vi) 24*l* 600 *ml* ÷ 12

Practice Time

(1) Deepthi poured 350*ml* of juice in the first bottle and 750*ml* of juice in the second bottle. How much of juice did she pour?

(2) A petrol pump sold 15*l* 500 *ml*, 20*l* 100*ml* and 50*l* 200*ml* of petrol to three persons. Find the total quantity of petrol sold ?

(3) A shop keeper sold 50*l* 500*ml* of sunflower oil and 35*l* 500*ml* of coconut oil. How many litres of oil did he sell?

(4) Mr.David bought 20l of paint. After painting his house he had 4l of paint left.How much paint did he use?

(5) An oil drum contains 60l of oil in it. If 22l 500ml of oil is taken out of it, find how much is left?

(6) Swetha purchased 500ml of milk. She used 200ml during the day. How much of milk is left over?

(7) There are two water tanks on the terrace of a building.One tank can hold 90l of water and the other one can hold 80l of water. How much more water can the first tank hold than the second one?

(8) If a jar fills 150ml of water, find how much of water 4 such jars can fill?

(9) One can can contain 3l 500ml of petrol. How much petrol can 8 cans contain?

(10) The capacity of one flask is 1l 500ml. What is the total capacity of 9 such flasks?

(11) Geetha poured 500ml of milk equally into 4 bottles. How much of milk does each bottle hold?

(12) A barrel holds 24l of water. If it is poured equally into 4 buckets, how much of water does each bucket hold?

(13) A can contains 10l 500ml of kerosene.If it is poured equally into 5 bottles, how much of kerosene does each bottle hold?

(14) Meera makes 7l 200ml of lime juice for her 6 friends. How much will each one get?

Activity

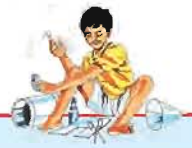

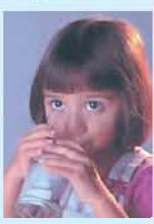

(1) How many glasses of water do you drink after the various activities you do in a day? Express the quantityin ***ml / l*** and fillup the table.

Activities	Glasses of water	***ml / l***

(2) Find out from your doctor the quantity of water you should drink everyday. Find out for yourself how much more or less water you have taken.

FunTime

Secret Numbers

Can you guess the secret number?
It is larger than half of 100
It is more than 7 tens and less than 8 tens
The tens digit is two more than the ones digit
Together the digits have a sum of twelve.
What is the secret number? Find it out.

Write set of clues for a secret number of your own.Then give it to a friend to guess your secret number?

Volume

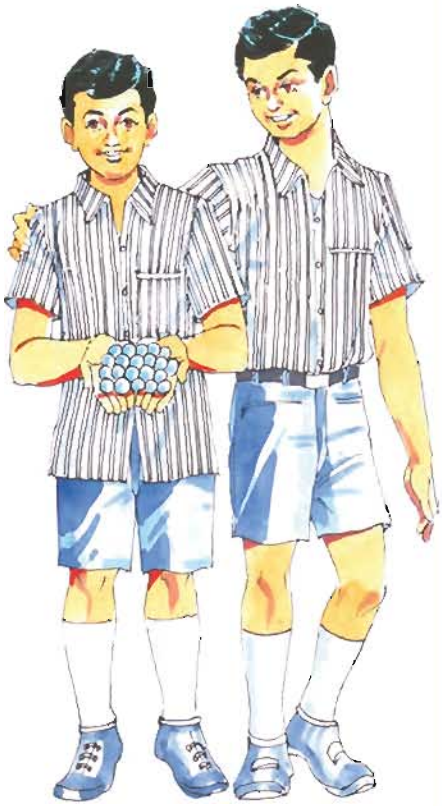

Ezhilan at the end of his play, came with a lot of marbles in his hand. His brother Akilan said, "Why do you have so many marbles in your hand". He replied, "I was playing marble game with my friends." Akilan asked his brother, "Let us make a simple measuring glass with these marbles and observe the procedure of making measuring glass."

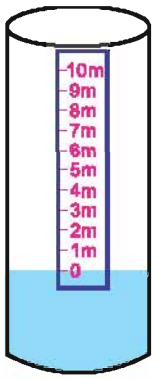

Akilan took a glass tumbler. He poured some water in the tumbler. Outside the glass tumbler, he stuck a white paper. He marked the initial water level as 0 in the white paper.

He took a few similar sized marbles. He dropped one marble inside the tumbler. The water level raised a little, and then he marked the water level as 1 marble (1 m). Similarly, he dropped the other marbles one by one and marked the respective water levels as 2m, 3m, 4m and so on

Then he removed all the marbles from the tumbler. The water level came back approximately to 0 level.

Now, observe the simple measuring glass prepared by Ezhilan and Akilan.

Using this measuring glass, we can measure the water level raised by the immersion of different objects which get completely immersed in water.

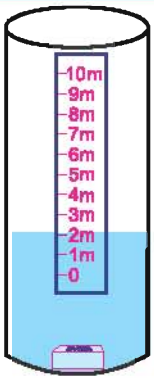

Ok. Let me drop an eraser in the glass. Akilan said, the water level immediately raised to approximately 2 m level.

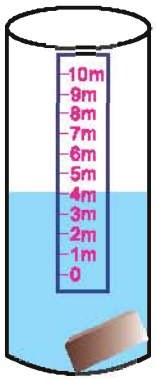

Then he dropped an iron piece in the glass. Since the iron piece is bigger in size the water level raised upto approximately 4 m level

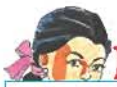

Ezhilan dropped various objects like lemon, onion, potato and coins in the measuring glass and noted down the water level accordingly.

Note

Before you drop each object in the measuring glass ensure that the water level should be at 0 level.

Group Activity

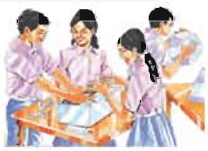

Prepare a measuring glass yourself, drop different objects into it and mark the water level as given in the above guidelines.

Fill up the given table.

Things	Water Level

Shall we arrange the match boxes

In the following each diagram pattern, count the number of match boxes and write in the given box.

1)

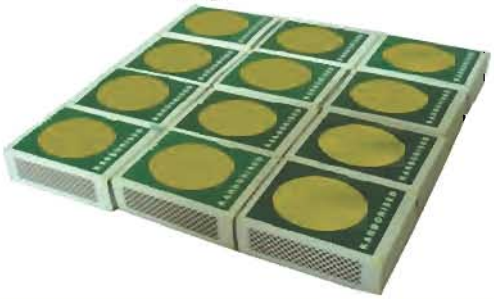

2)

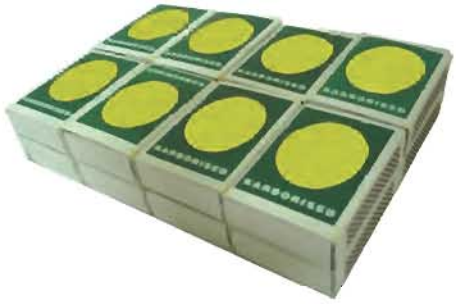

3)

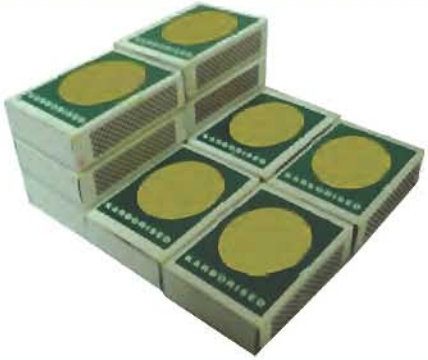

4)

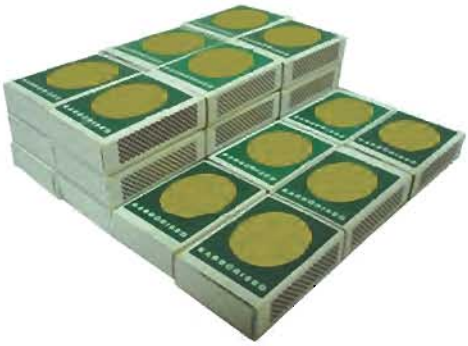

5)

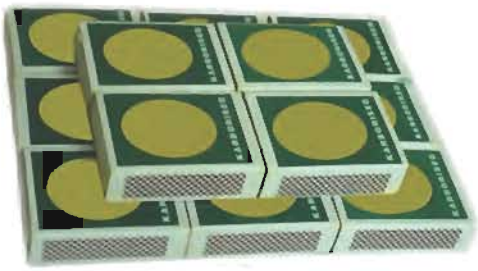

Group Activity

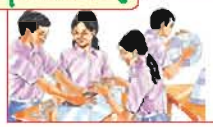

Make different patterns using empty match boxes and count them.

Arrangement of Bricks

Different arrangement patterns with bricks are given below. Find the number of bricks used and write in the given box.

1)

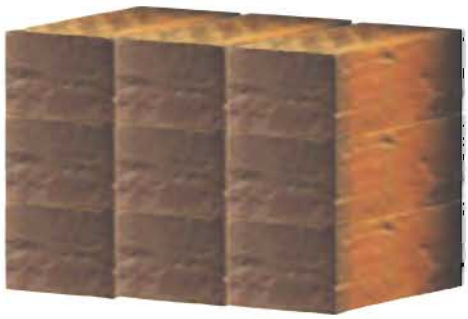

2)

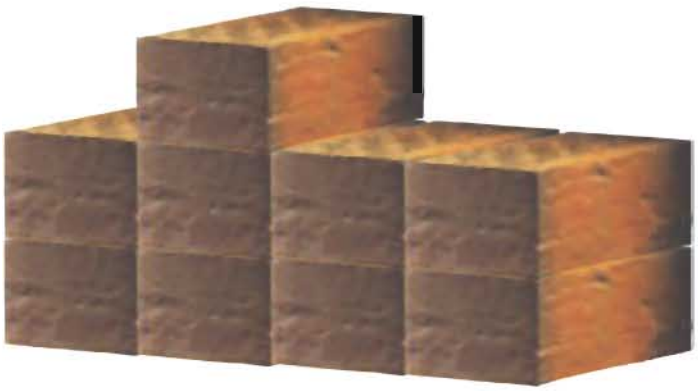

3)

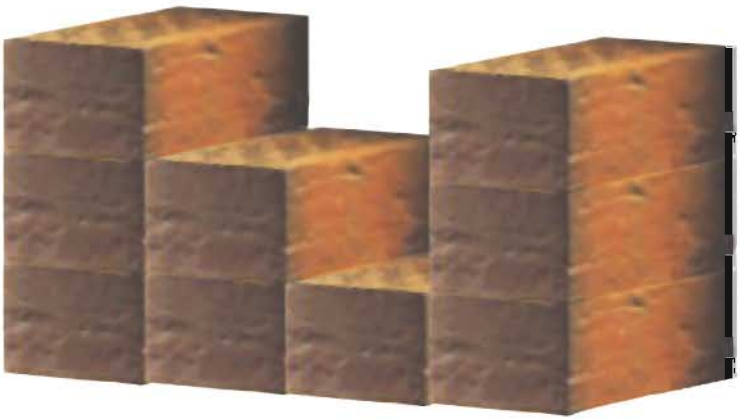

Eventhough, they differ in pattern, their volume is same.

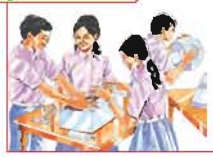

Group Activity

Arrange some more different patterns with 9 bricks.

Forming Solid Shapes

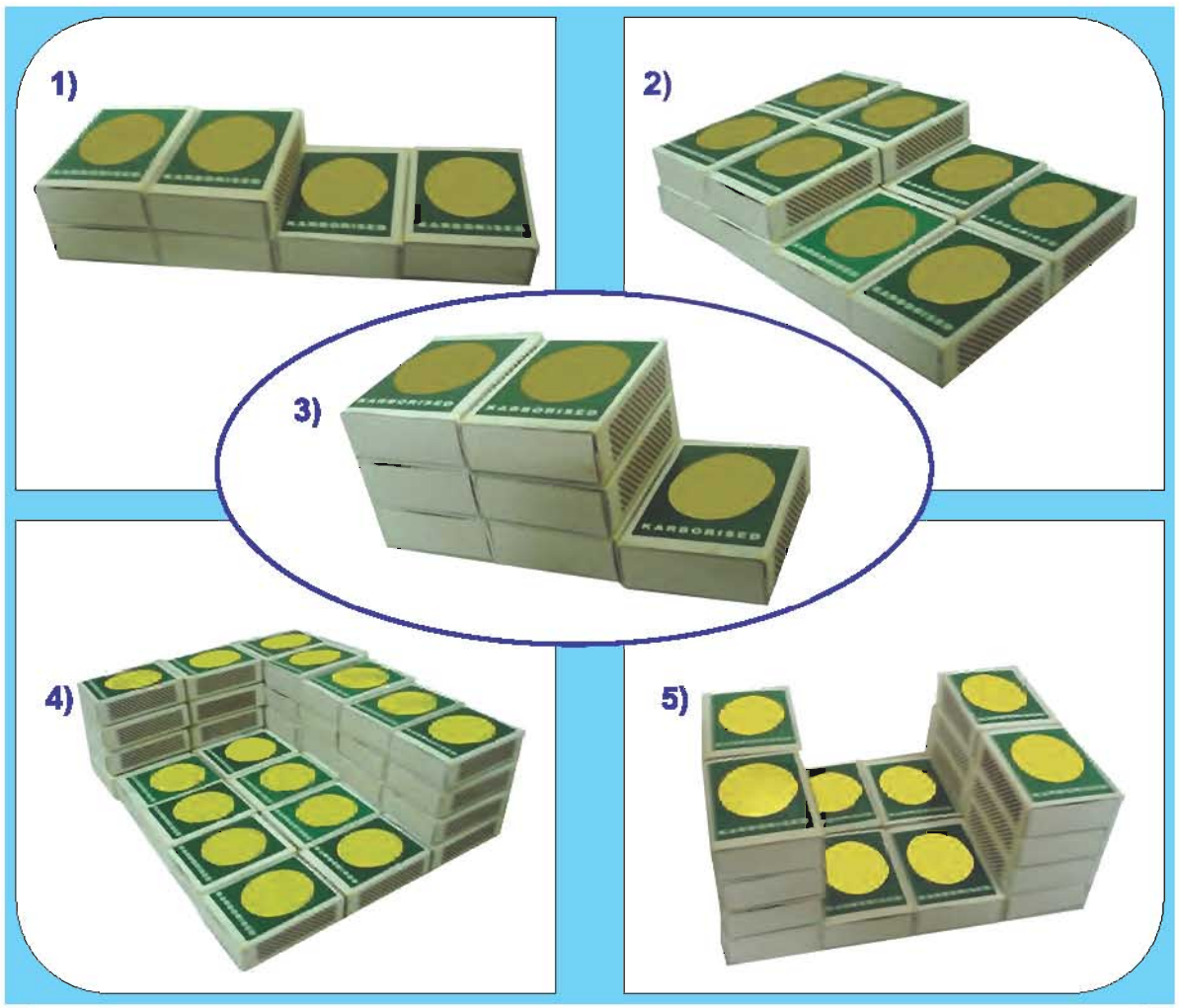

Observe the patterns given below. Count the number of match boxes and write it. Also count the number of match boxes required to complete the solid shape. Then, count the total number of match boxes present in the full solid shape.

Sl. No.	Number of match boxes in the given picture	Number of match boxes needed to complete it	Total number of match boxes in the full solid shape
1.			
2.			
3.			
4.			
5.			

Practice Time

Find the number of match boxes in each figure by counting them and write it in the box given below.

1.

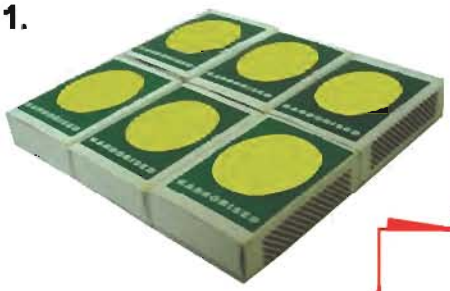

2.

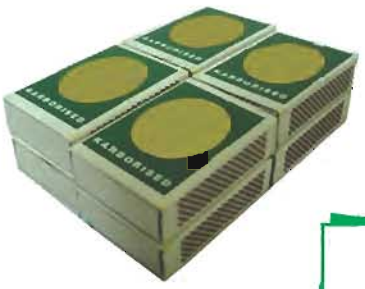

3.

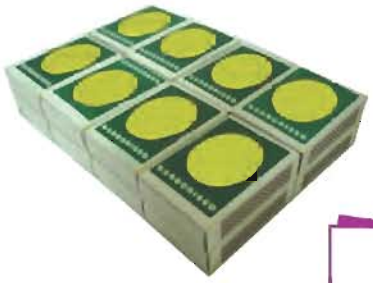

4.

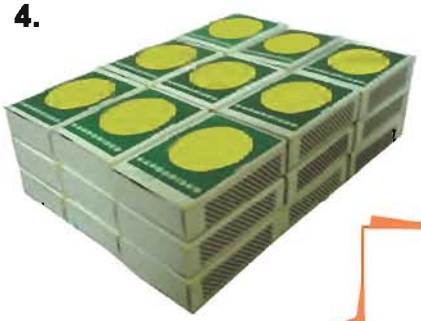

5.

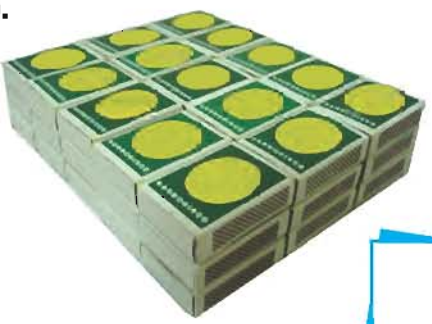

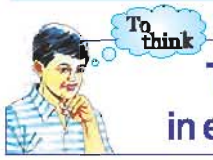

There is an another way to find the number of match boxes in each pattern without counting? Find it.

5 Time

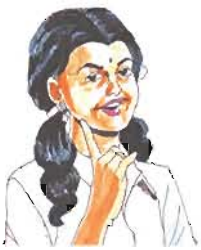

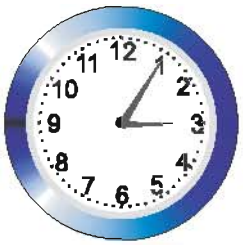

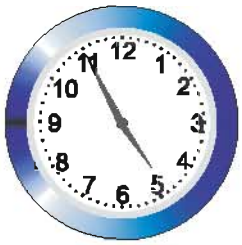

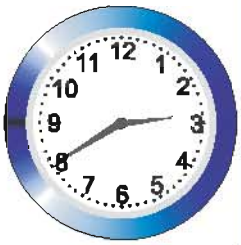

What time does each clock show?

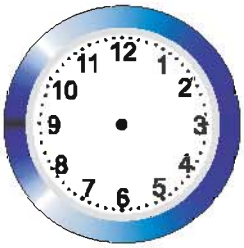

Draw the hands of the clocks for the time given below:

11:10

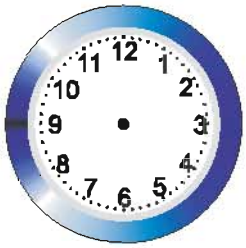

07:55

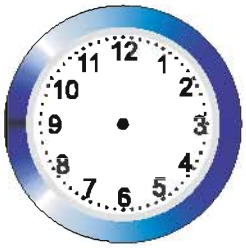

04:45

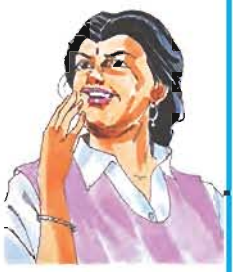

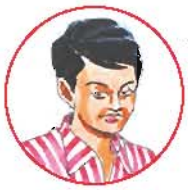

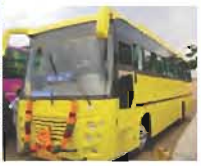

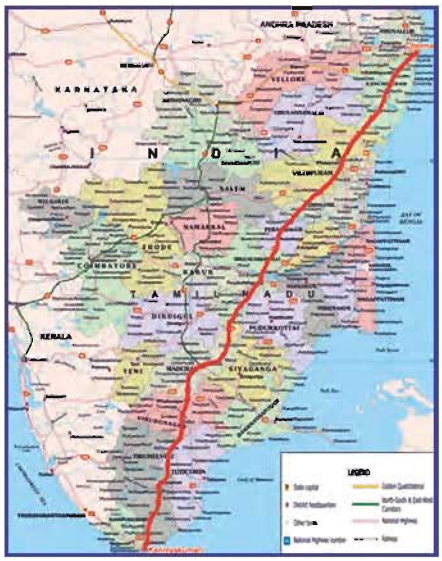

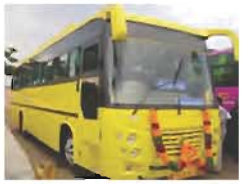

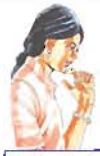

Anand travelled from Chennai to Kanniyakumari by bus. He noted that the time of departure and the time of arrival at various places. Observe the time schedule and answer the question given below.

Name of the Places	Time of arrival	Time of departure
Chennai	–	06:30 a.m
Tambaram	07:25 a.m	07:30 a.m
Tindivanam	09:45 a.m	09:55 a.m
Villupuram	11:05 a.m	11:15 a.m
Trichy	02:10 p.m	02:40 p.m
Madurai	04:55 p.m	05:05 p.m
Virudhunagar	05:55 p.m	06:00 p.m
Tirunelveli	08:10 p.m	08:20 pm
Kanniyakumari	09:35 p.m	–

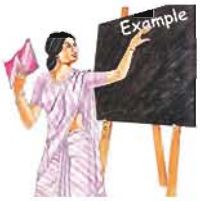

Remember

60 Seconds = 1 minute
60 Minutes = 1 hour

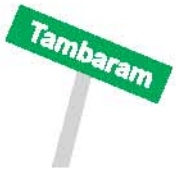

How long did the bus stop at Tambaram?

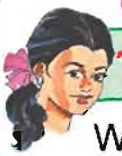

Time of departure at Tambaram	=	7:30 a.m
Time of arrival at Tambaram	=	– 7:25 a.m
The duration of time, the bus stopped at Tambaram	=	0:05 minutes

Usually it is read as 5 minutes

Try these

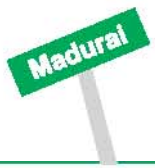

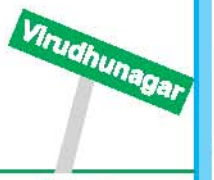

What is the time taken to travel from Madurai to Virudunagar?

Time of arrival at Virudhunagar =
Time of departure from Madurai =
Time travelled =

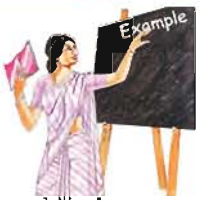

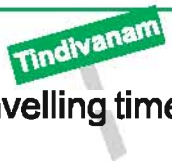

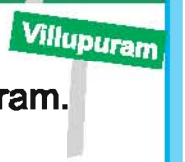

Find the travelling time from Tindivanam to Villupuram.

Arrival time at Villupuram	=	11 05 a.m
Departure time from Tindivanam	=	– 09 55 a.m
Travelling time	=	

Note:

Hour	Minutes
(11 – 1) = 10	(60 + 5 = 65)
~~11~~	~~05~~
– 09	55
1	10
= 1hr 10 min	

When subtracting 55 min from 5 min, convert 1 hour into minutes and add with the 05 minute and then subtract

11 - 1 = 10 Hr
1 Hr = 60 Min.
05 + 60 = 65 Min.
65 - 55 = 10 Min.

Subtract the hours.

10 - 9 = 1 Hour

Travelling time from Tindivanam to Villupuram = 1 hr 10 min.

Try these

Find the travelling time from Chennai to Villupuram.

Chennai

Villupuram

Arrival time at Villupuram =

Departure time at Chennai =

Travelling time =

Practice Time

Using the travelling schedule, find the answers for the following:

1) Calculate the travelling time from Madurai to Kanyakumari.
2) How long did the bus stop at Madurai?
3) Find the travelling time from Trichy to Tirunelveli.

Example

Villupuram

Tirunelveli

Find the travelling time from Villupuram to Tirunelveli.

Arrival time at Tirunelveli	=	8	:	10 p.m
Departure time at Villupuram	=	– 11	:	15 a.m
Travelling time	=			

Know this

To subtract a.m from p.m, 12 hours should be added to p.m.

		Hr		Min
		(20–1) = 19	(10+60) =	70
Arrival time at Tirunelveli (12 : 00 + 8 : 10 = 20 : 10)	=	20	:	10
Departure time at Villupuram	=	– 11	:	15
Travelling time	=	8		55

Hence, the travelling time from Villupuram to Tirunelveli is 8 hr 55 min.

Practice Time

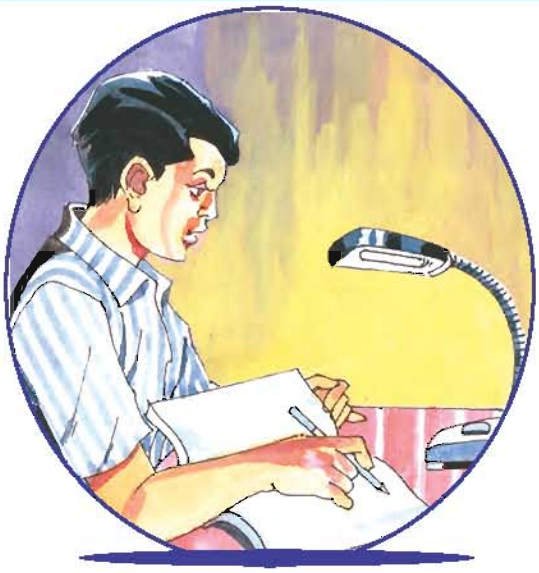

Using the travelling schedule, find the answers for the following:

1) Find the travelling time from Tindivanam to Madurai.
2) Calculate the travelling time from Chennai to Kanniyakumari.
3) Find out the travelling time from Vilupuram to Virudhunagar.

From Joseph's diary:

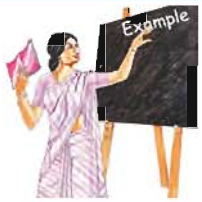

Joseph has noted his one day schedule in his diary. Find out the time duration for each of his activity.

Activity	From	To	Time Duration Hr	Min
In the morning				
Gets up	6 : 00 a.m			
Bathing	6 : 00 a.m	6 : 50 a.m		
Prayer	6 : 50 a.m	7 : 00 a.m		
Study time	7 : 00 a.m	8 : 30 a.m	1	30
Break fast	8 : 30 a.m	8 : 45 a.m		
Going to school	8 : 45 a.m	9 : 00 a.m		
At School				
Morning Prayer	9 : 20 a.m	9 : 30 a.m		
Forenoon Study time	9 : 30 a.m	12 : 40 p.m	3	10
Lunch break	12 : 40 p.m	2 : 00 p.m	1	20
Afternoon study time	2 : 00 p.m	4 : 10 p.m	2	10
Evening prayer	4 : 10 p.m	4 : 20 p.m		
In the evening				
Playing games	4 : 30 p.m	6 : 00 p.m		
Home work	6 : 00 p.m	6 : 45 p.m	0	45
Study time	6 : 45 p.m	7 : 30 p.m	0	45
Watching T.V	7 : 30 p.m	8 : 15 p.m		
Dinner	8 : 15 p.m	8 : 30 p.m		
Goes to bed	8 : 30 p.m	–		

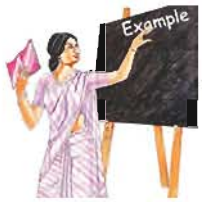

Find the forenoon and afternoon study time in school:

		Hr	Min
Forenoon study time	=	3	10
Afternoon study time	=	+ 2	10
Total study time in school	=	5	20

Forenoon and afternoon study time in school is 5 hrs and 20 min.

Find the time taken by Joseph to complete his home work and study at home?

		Hr	Min
Forenoon study time	=	1	30
Evening study time	=	0	45
Time taken to complete his home work	= +	0	45
Total time	=	3	00

Add the Minutes

45 + 45 + 30 = 120 min

Convert the minutes into hour

120 ÷ 60 = 2 Hrs

Add the hours

2 + 1 = 3 Hrs

So, time taken to study and complete his home work at home is 3 hrs.

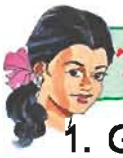

Try these

(From the Joseph's diary)

1.

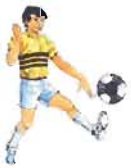

Get the total time taken for finishing breakfast and dinner.
2.

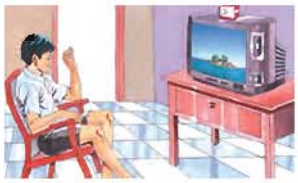

Calculate the total time taken for prayer at home and at school.
3.

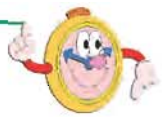

Find the time taken for playing and watching T.V?

Practice Time

1. A person travelled 4 hrs 40 min by train, 1 hr 15 min by bus to reach his home town. How much of time did he spend in travelling?
2.

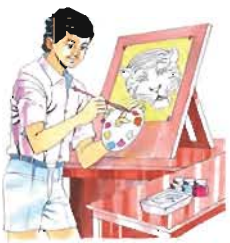

An artist started his drawing at 6:30 a.m and finished at 11:50 a.m. How much of time did he spend on drawing?

3.

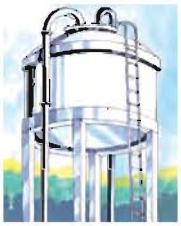

A departmental store, stopped the sale of goods from 1:30 p.m to 4:00 p.m. How long were goods not sold at the store?

4. An overhead tank takes 2 hrs 50 min to get it completely filled up. It takes 3hrs 45 min to distribute water to all the houses. Find out the time required for the tank to fill up completely and distribute it to all the houses?

5. An exhibition in a school started at 10:30 a.m and ended at 3:00 p.m. Find the time duration of the exhibition.

Activity

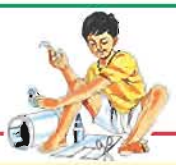

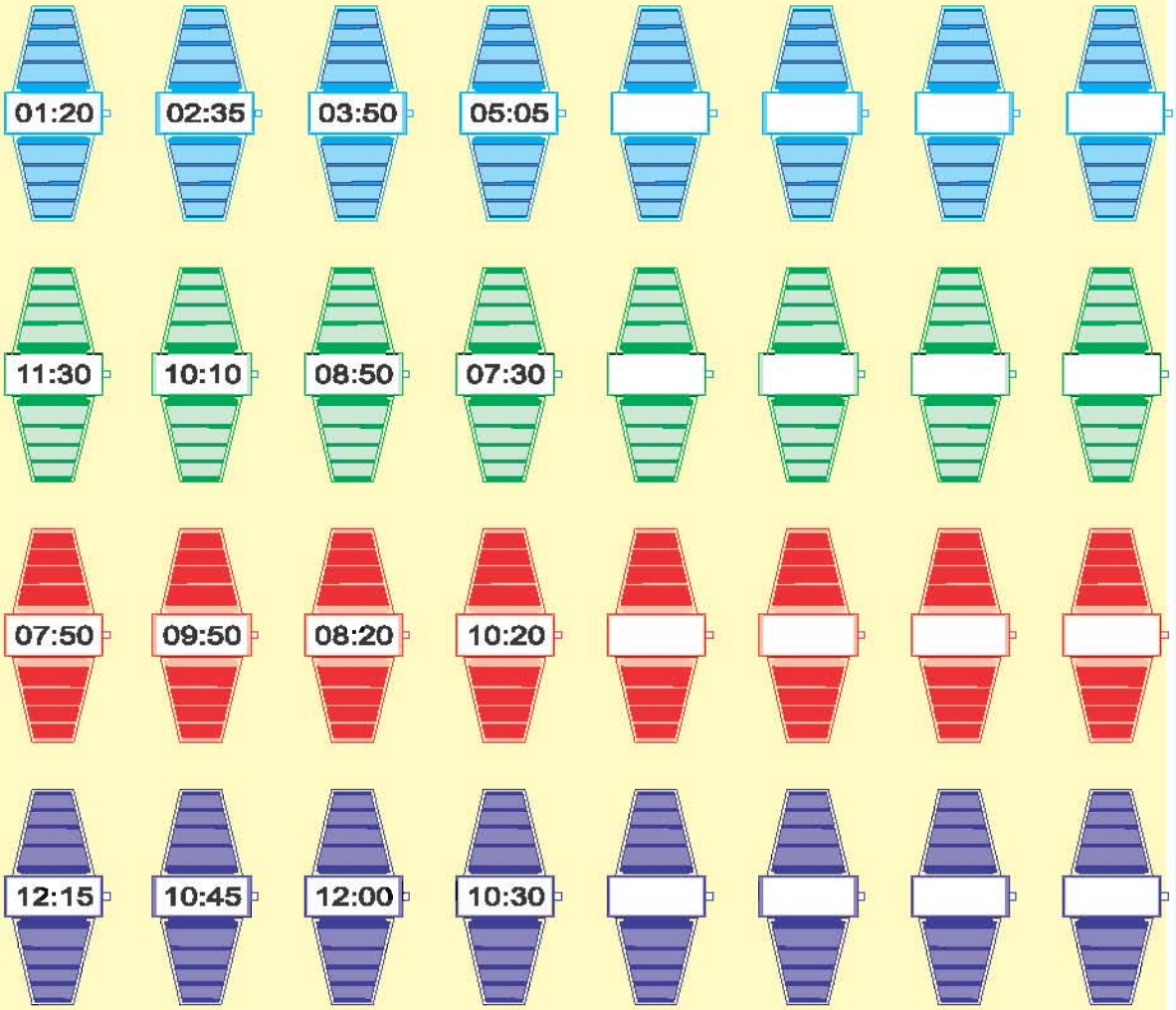

Carefully, observe the time sequence shown by the watches in each row. Find the time for the last four watches in each row.

6 Money

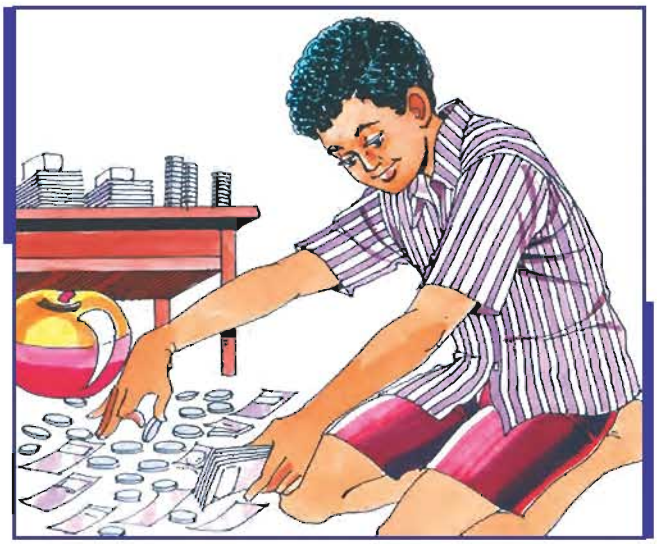

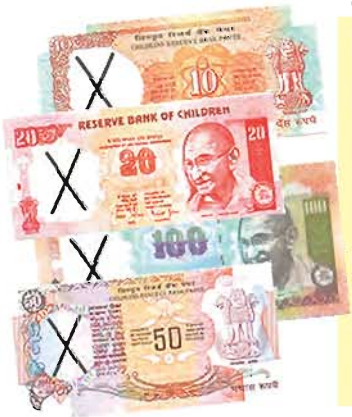

Naveen opened his filled up savings box. He found the currency notes and coins. They were as follows.

Number of 10 Rupee notes	-	25
Number of 5 Rupee coins	-	40
Number of 1 Rupee coins	-	150
Number of 20 Rupee notes	-	10
Number of 100 Rupee notes	-	4
Number of 50 Rupee notes	-	8
Number of 2 Rupee coins	-	45

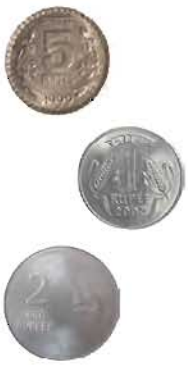

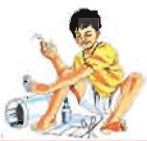

Activity **Shall we count the total value of his savings?**

		₹
Value of 100 Rupee Notes	100 × 4	400
Value of 50 Rupee Notes		
Value of 20 Rupee Notes		
Value of 10 Rupee Notes		
Value of 5 Rupee coins		
Value of 2 Rupee Coins	2 × 45	90
Value of 1 Rupee Coins		
Total		

Total value is

Activity

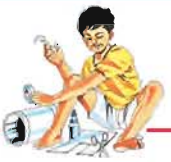

He distributed ₹ 550 to his sister Radha.

(i) Find out 3 possible denominations of arriving at ₹ 550.

One example is given to you

Number of denominations					Amount
₹ 50	x	5	=	₹	250.00
₹ 10	x	20	=	₹	200.00
₹ 2	x	30	=	₹	60.00
₹ 1	x	40	=	₹	40.00
		Total	=	₹	550.00

(ii)

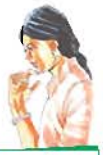

How much money is left with him?

Remember

₹ 1 = 100 paise

Addition

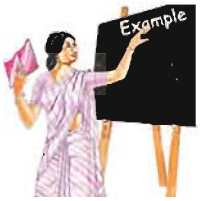

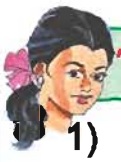

Find the total amount of ₹ 37.50, ₹ 473.75, ₹ 6,076.50 and ₹ 9.50.

	122
₹	37.50
₹	473.75
₹	6,076.50
₹	9.50
₹	6,597.25

Add the paise

50 + 50 + 75 + 50 = 225 paise

Convert the paise into ₹

225 ÷ 100 = ₹ 2 and 25 paise

Add the ₹

9 + 6076 + 473 + 37 + 2 = ₹ 6,597

Try these

1) Answer the following:
   - i) ₹ 645.75 + ₹ 760.50 + ₹ 135.50
   - ii) ₹ 4375.50 + ₹ 8436.50 + ₹ 9647.75

2) Find the total amount.
   - i) ₹ 8000.50, ₹ 6366.50 and ₹ 2322.50
   - ii) ₹ 9600.50, ₹ 35.50 and ₹ 205.50

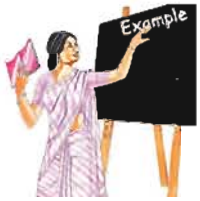

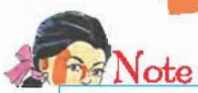

In a shop, the sale value of three consecutive days are ₹ 436.75, ₹ 278.75 and ₹ 678.75 respectively. What is the total sale value?

			122 1
Sale value of first day	=	₹	436.75
Sale value of second day	=	₹	278.75
Sale value of third day	=	₹	678.75
Total value	=	₹	1,394.25

Add the Paise
75 + 75 + 75 = 225 P
Convert into ₹
225 ÷ 100 = ₹ 2 and 25 P
Add the ₹
678 + 278 + 436 + 2
= ₹ 1,394

The total value of sales for 3 days is ₹ 1,394.25

To teacher: Similarly, more statement sums can be assigned to students for practice.

Subtraction

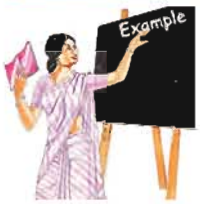

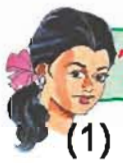

Subtract ₹ 739.75 from ₹ 5,269.50

					18		14		
	4	12	5		8		4	10	
₹	~~5~~	~~2~~	~~6~~	~~9~~	.	~~5~~		~~0~~	
₹			7	3	9	.	7	5	
₹	4	5	2	9	.	7	5		

When we subtract 75 paise from 50 paise convert ₹ 1 into paise add with 50 paise and then subtract.

5269 - 1 = ₹ 5268
₹ 1 = 100 paise
100 + 50 = 150 paise
150 - 75 = 75 paise
Subtract the ₹
5268 - 739 = ₹ 4529

Try these

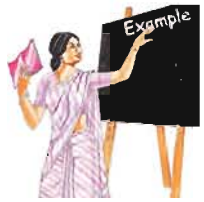

(1) Find the answer:

i) ₹ 684.75 – ₹ 294.50

ii) ₹ 188.00 – ₹ 88.00

iii) ₹ 6,846.50 – ₹ 436.75

(2) Subtract ₹ 1984.75 from ₹ 2144.50

(3) Find the difference between ₹ 12.75 and ₹ 6888.50

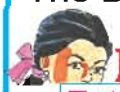

A person had ₹ 6435 and he spent ₹ 745.50.
How many rupees does he have now?

			5	13	12	14 100
Amount had	=	₹	~~6~~	~~4~~	~~3~~	~~5~~ . ~~00~~
Amount spent	=	₹		7	4	5 . 50
Balance	=	₹	5	6	8	9 . 50

The Balance Amount is ₹ 5689.50

When we subtract 50 paise from 00 paise, convert ₹ 1 into paise, add with 00 paise and then subtract.

6435 - 1 = ₹ 6434
₹ 1 = 100 paise
100 + 0 = 100 paise
100 - 50 = 50 paise
Subtract the ₹
6434 - 745 = ₹ 5689

Note

To teacher: Similarly, more statement sums can be assigned to students for practice.

Multiplication

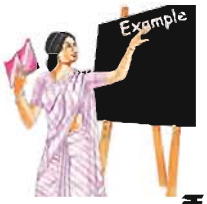

Find the answer ₹ 543.75 × 15.

₹	543.75 × 15
₹	8156.25

Multiply the paise
75 × 15 = 1125 paise

75 × 15
375
75
1125

Convert the paise
Into ₹ 1125 ÷ 100
= ₹ 11 25 P

```
      11
100 ) 1125
      100
      125
      100
       25
```

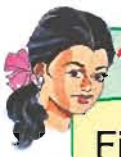

Multiply the ₹
543 × 15 = ₹ 8145
Add the rupees
8145 + 11 = ₹ 8156

543 × 15
2715
543
8145

Try these

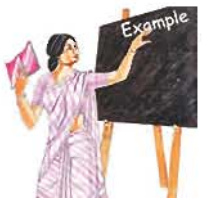

Find the answer

i) ₹ 355.50 × 7
ii) ₹ 960.75 × 8
iii) ₹ 66.75 × 9
iv) ₹ 212.50 × 11
v) ₹ 243.50 × 12

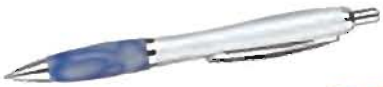

The cost of 1 pen is ₹ 15.50.
Find the cost of 7 such pens?

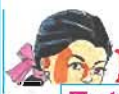

Cost of 1 pen	= ₹	15 . 50
Cost of 7 pens	= ₹	15 . 50 × 7
Total cost	= ₹	108 . 50

The cost of 7 pens is ₹ 108. 50

Multiply the paise
50 × 7 = 350 P
Convert into Rupees
350 ÷ 100 = ₹ 3. 50
Multiply the Rupees
15 × 7 = ₹ 105
Add the Rupees with the Rupees
3 + 105 = ₹ 108

Note

To teacher: Similarly, more statement sums can be assigned to students for practice.

Division

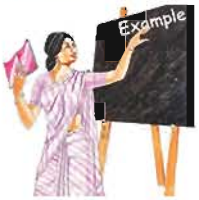

Find the answer ₹ 6834.00 ÷ 12.

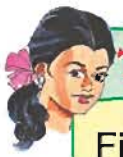

₹ 6834.00 ÷ 12 = ₹ 569.50

Divide the ₹
6834 ÷ 12 = ₹ 569

```
      569
12 ) 6834
     60
     83
     72
     114
     108
       6
```

Try these

Find the answer

i) ₹ 787.50 ÷ 5

ii) ₹ 24.00 ÷ 6

iii) ₹ 7286.00 ÷ 8

iv) ₹ 6529.50 ÷ 9

v)

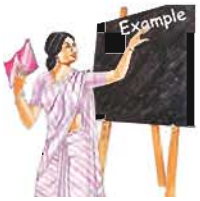

₹ 4375.50 ÷ 25

Convert the remainder ₹ 6 into paise and add with 00 paise
6 × 100 = 600 paise
600 + 00 = 600 paise
Divide the paise
600 ÷ 12 = 50 paise

```
      50
12 ) 600
     60
     00
      0
      0
```

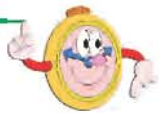

An institution equally distributed ₹ 26,000 to 40 persons. How much money does each person get?

```
      650
40 ) 26000
     240
      200
      200
        00
         0
         0
```

Amount distributed to 40 persons = ₹ 26000

Amount distributed to 1 person = ₹ 26000 ÷ 40

Amount paid to each person = ₹ 650

Practice Time

(1) A man bought a bureau for ₹ 6750, a table for ₹ 4550 and a chair for ₹ 950 for his house. What is the total value of the things he bought?

(2)

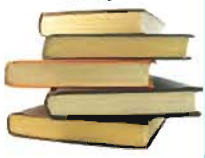

The price of 5 books are ₹ 35.00, ₹ 75.50, ₹ 275.00, ₹ 52.00 and ₹ 9.50 respectively. Find the total price of the books.

(3) In a bus, the collection made for 3 days are ₹ 4775.50, ₹ 5350.50 and ₹ 4785.50 respectively. Find the total collection for 3 days?

(4)

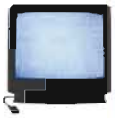

A person bought a Television set worth of ₹ 25, 000. He paid ₹ 12,375. Find the balance amount he has to pay.

(5) Sundar's bank balance is ₹ 76,350. How much more rupees he has to deposit in his account to reach the target of ₹ 80,000

(6) Bhoopathi's monthly salary is ₹ 25,000. He saved ₹ 6435. How much money has been spent?

(7)

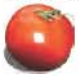

The cost of 1 metre cloth is ₹ 365. What will be the cost of 15 metres of cloth?

(8) The cost of 1 kg tomato is ₹ 15.50. Find the cost of 13kg tomatoes?

(9) The cost of 1 rice bag is ₹ 1750. Find the cost of 24 such rice bags?

(10) The cost of 8 kg of sweets is ₹ 1,200. What will be the cost of 1 kg sweets?

(11) A person found that ₹ 30,600 in his R.D.passbook after one year. What is his monthly contribution towards the R.D.?

Educational Tour

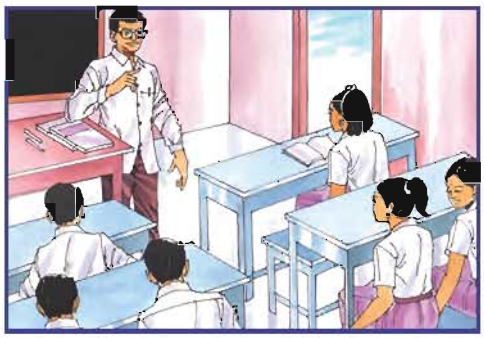

H.M. : Dear students, we have planned to go on an educational trip next week .

Students : How many students can participate sir? How much money we need to pay?

H.M. : Each one should pay ₹ 175 and only 55 students can participate.

If each student pays ₹ 175, how much money can be collected from 55 students?

Money collected from 1 student	=	₹ 175
Money collected from 55 students	=	₹ 175 × 55
Total	=	₹

Students successfully completed their educational tour.

H.M. : Dear students, was the trip useful to you?

Students : Yes Sir.

H.M. : Do you know the total expenditure of the trip?

Students : We are eagerly waiting to know about the expenditure sir?

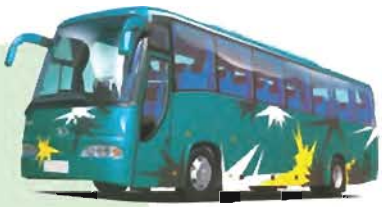

H.M : We spent ₹ 4925 towards hiring the bus, ₹ 2250 for food and ₹ 1350 for other expenses. Can you calculate the total expenditure?

Bus fare	=	₹ 4925
Food	=	₹ 2250
Other expense	=	₹ 1350
Total expenditure	=	₹

H.M. : Can you calculate the balance money?

Money collected	=	₹
Money spent	=	₹
Money left	=	₹

Students : What shall we do with the balance money sir?

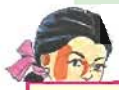

H.M. : I am going to distribute the remaining money to all the 55 students. Can you guess how much money will each one get?

Balance money	=	₹
Amount to be given to each student	=	₹ ÷ 55
Each one gets	=	₹

Note

In this incident, we have used all the four fundamental operations such as addition, subtraction, multiplication and division. You can also think of such incidents and create problems.

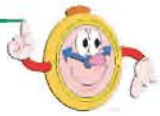

Practice Time

(1) Praveen earns ₹ 16,500 per month. He spent ₹ 1,750 for rent, ₹ 500 for entertainment and ₹ 2,300 for children's education and spent the remaining money for food and savings. How much money did he spend for food and savings?

(2) A person bought a Computer for ₹ 24,500, refrigerator for ₹ 12,750, and a washing machine for ₹ 12,525 in a shop. He gave ₹ 50,000 to the shop keeper. How much money he can get back from the shop keeper?

(3)

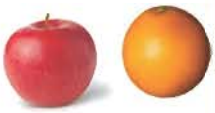

Shankar bought 6 apples each costing ₹ 12 and 12 oranges each costing ₹ 3.50. He gave ₹ 200 to the fruits-seller. How much amount will he get back?

(4) Arul saves ₹ 3,500 every month in a bank for one year. At the end of the year, he distribute the sum equally to his three daughters. How much will each daughter get?

Activity

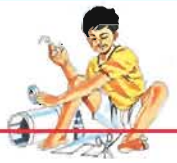

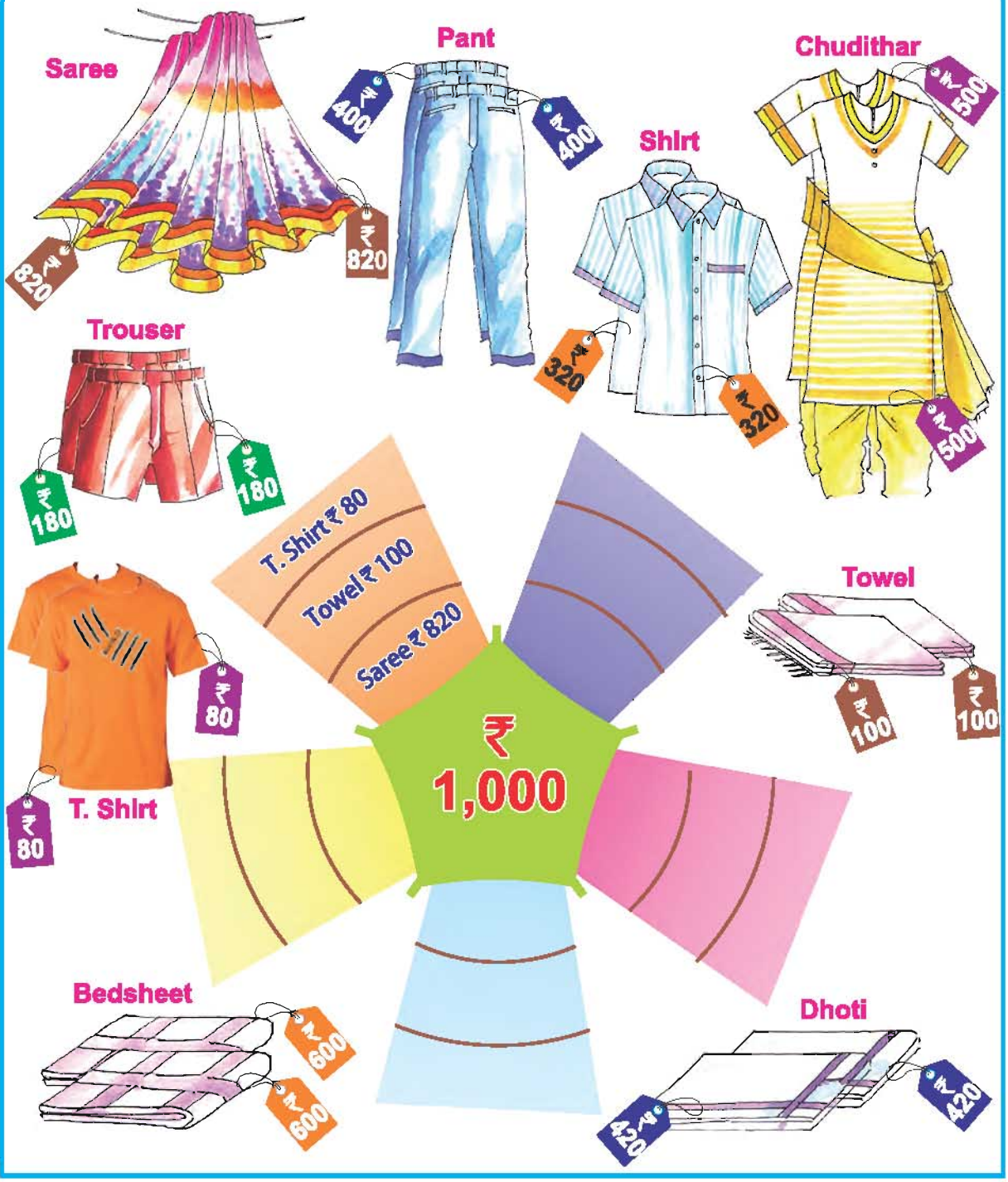

Five friends went to a textile shop. Each person had ₹ 1,000. Each one wanted to buy any three things mentioned below for ₹ 1,000. Guess the things bought by them and fill up the blanks.

Work Sheet

Answer the following.

(1) Kavitha made 10 *l* 500 *ml* of juice for her 10 friends, then each friend gets _____.

i) 1 *l* 500 *ml* ii) 1 *l* 50 *ml*

iii) 105 *l* iv) 1000 *l*

(2) Rama went to bed at 10 p.m. And she woke up 6.30 a.m. She slept for _____ hours.

i) $6\frac{1}{2}$ hrs. ii) $4\frac{1}{2}$ hrs. iii) $5\frac{1}{2}$ hrs. iv) $8\frac{1}{2}$ hrs.

(3) A train starts at 3 p.m. And reaches Kanniyakumari the next day at 9 a.m. The time taken by the train will be _____.

i) 6 hrs. ii) 9 hrs.

iii) 12 hrs. iv) 18 hrs.

(4) The correct time for 75 minutes after 3 p.m. is _____ .

i) 3 : 45 p.m. ii) 3 : 75 p.m.

iii) 4 : 15 p.m. iv) 4 : 75 p.m.

(5) A four hour film ends at 5 : 15 p.m. The film started at _____.

i) 9 : 15 p.m. ii) 1 : 15 p.m.

iii) 9 : 15 a.m. iv) 1 : 15 a.m.

(6) Sekar spent ₹ 15.00 for four note books and ₹ 3.50 for two pencils. The total amount spent by Sekar is _____.

i) ₹ 67.00 ii) ₹ 18.50 iii) ₹ 37.00 iv) ₹ 60.00

(7)

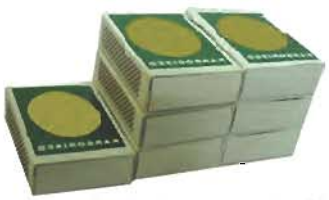

From the figure, the number of match boxes are _____.

i) 8 ii) 5

iii) 4 iv) 7

Mathematics

Shall we . . .
Make a cone

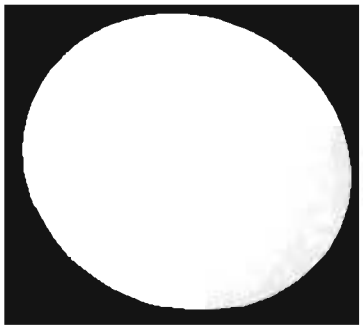
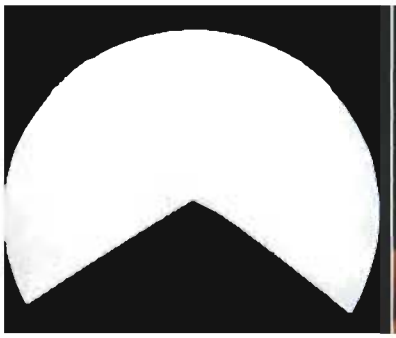
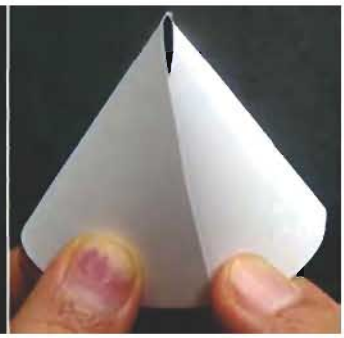
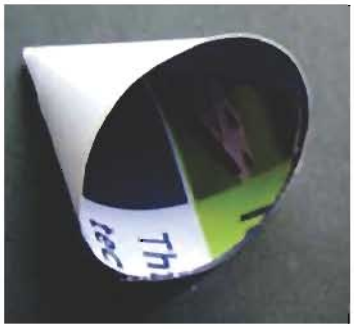
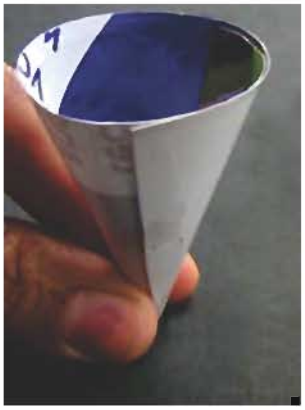
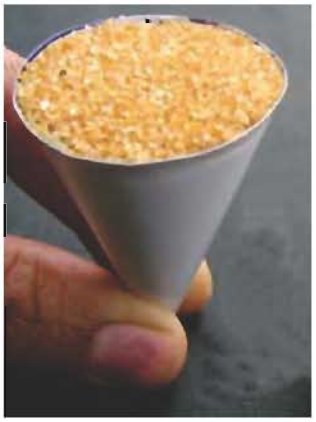

Try a rectangle from a circle . . .

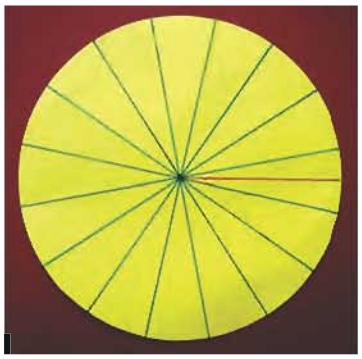
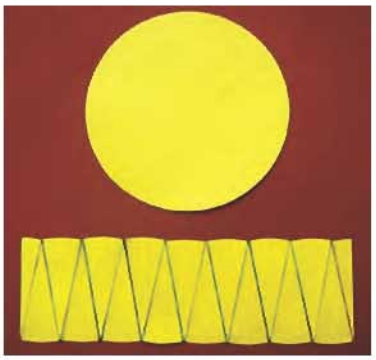
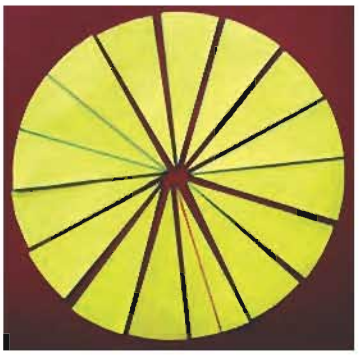
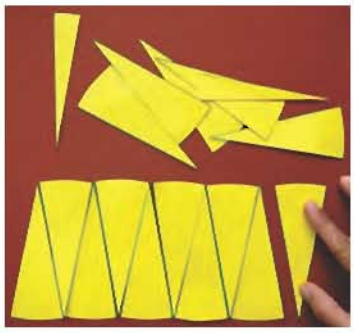
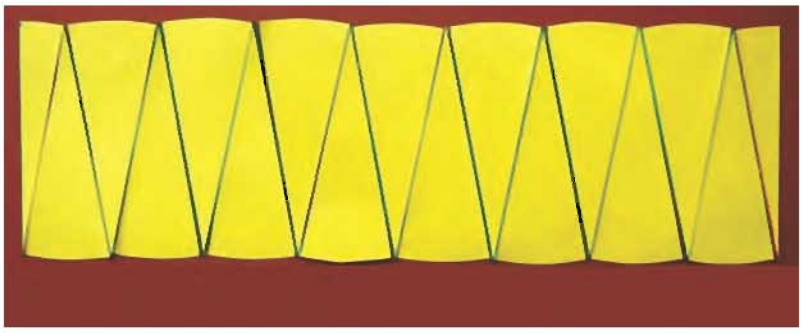